Mathematics – Grade 1
Numbers from 1-10

Exercise 1. Listen and repeat

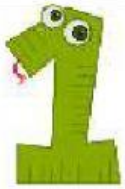 One	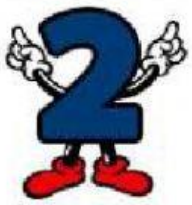 Two
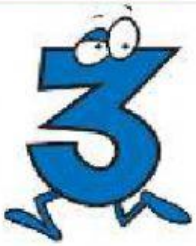 Three	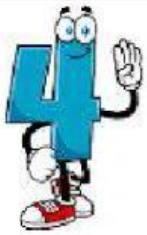 Four
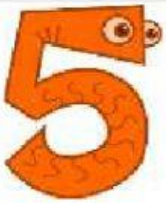 Five	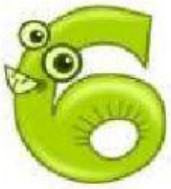 Six

LIVEWORKSHEETS

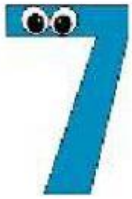 Seven	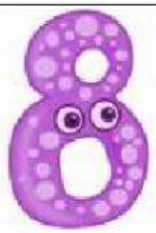 Eight
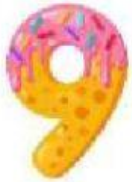 Nine	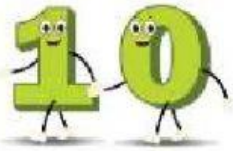 Ten

Exercise 2: Count how many objects are there and choose the number

How many notebooks are there? 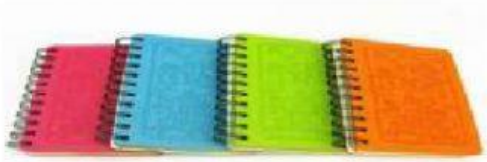	four	six	three
How many pencils are there? 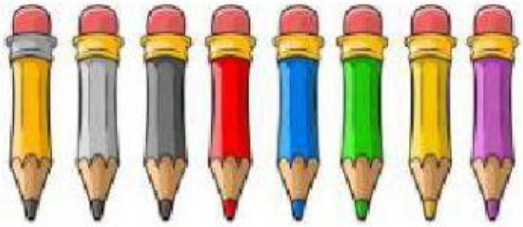	five	nine	eight

LIVEWORKSHEETS

How many baseballs are there? 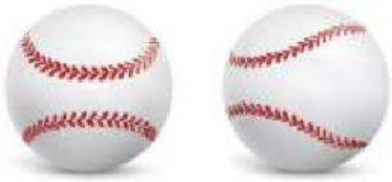	three	two	five
How many paper cups are there? 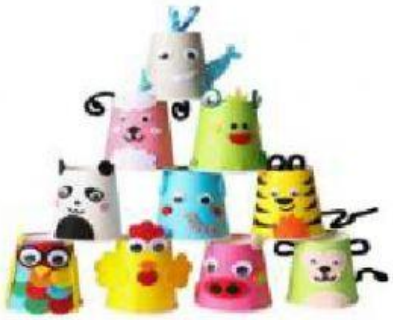	ten	eight	seven
How many lollipops are there? 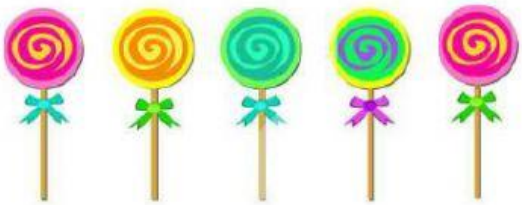	six	five	one
How many dragon balls are there? 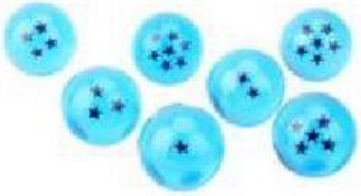	five	nine	seven

LIVEWORKSHEETS

How many birds are there? 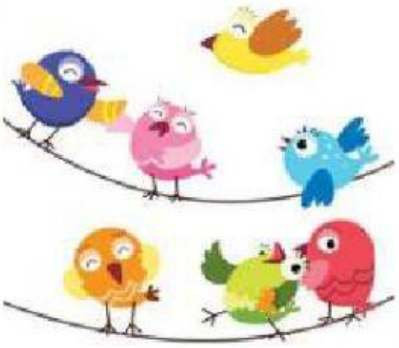	six	seven	four
How many cats are there? 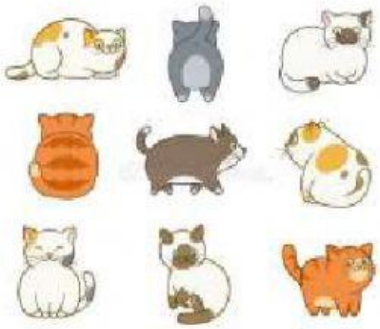	seven	ten	nine

LIVEWORKSHEETS

Exercise 3: Match the number with word.

Seven	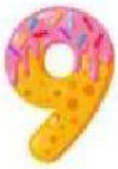	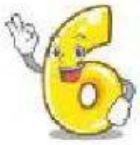	Eight
Four	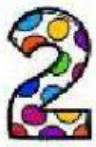	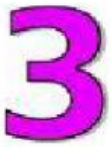	Six
Nine	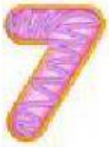	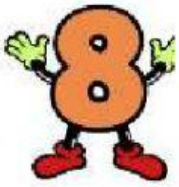	Ten
Two	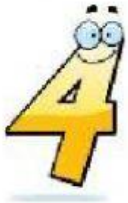	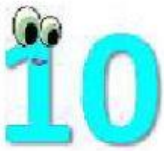	One
Five	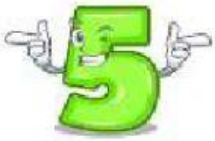	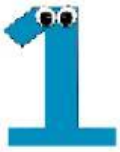	Three

LIVEWORKSHEETS