Mathematics – Grade 1

Bigger, Smaller, Biggest, Smallest

Exercise 1. Listen and repeat.

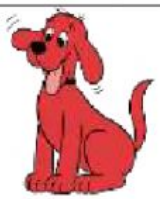 Bigger	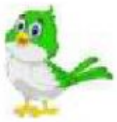 Smaller
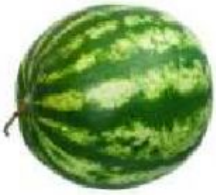 Biggest	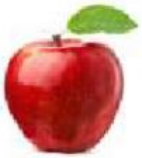 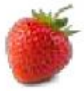 Smallest

Exercise 2. Match the word with its meaning

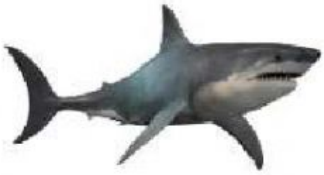 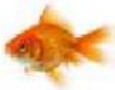 Smaller	To hơn
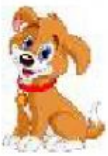 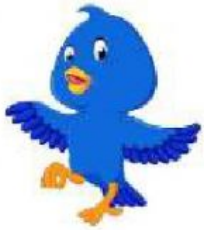 Bigger	Nhỏ hơn

LIVEWORKSHEETS

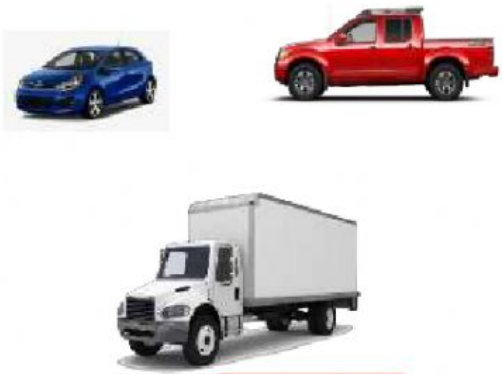

Biggest

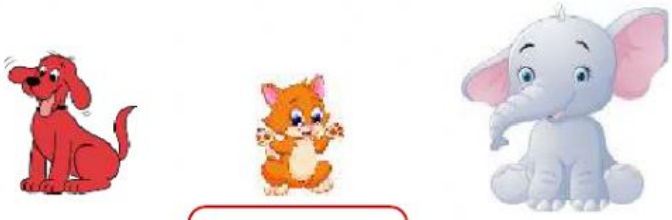

Smallest

Nhỏ nhất/ bé nhất
To nhất/ lớn nhất

Exercise 3. Tick

1.

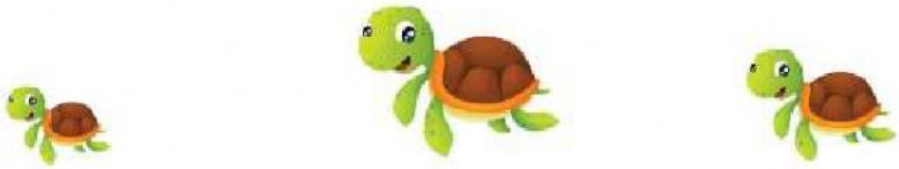

Which turtle is the **smallest**?

☐ ☐ ☐

LIVEWORKSHEETS

2. Which mango is **bigger**?

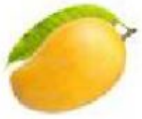

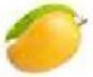

3. Which square is the **biggest**?

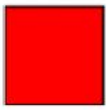

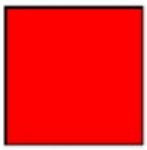

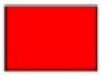

4. Which ball is **smaller**?

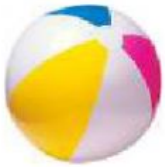

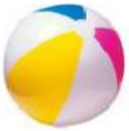

LIVEWORKSHEETS