Gases, Liquids and Solids

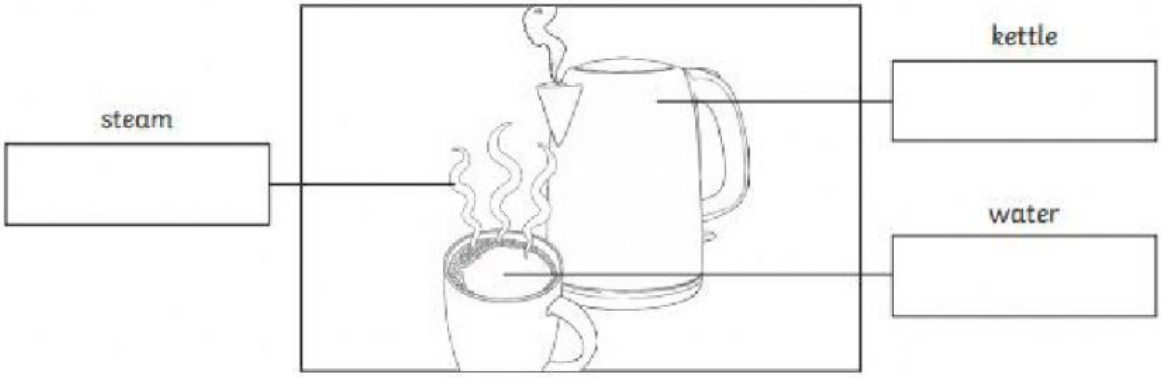

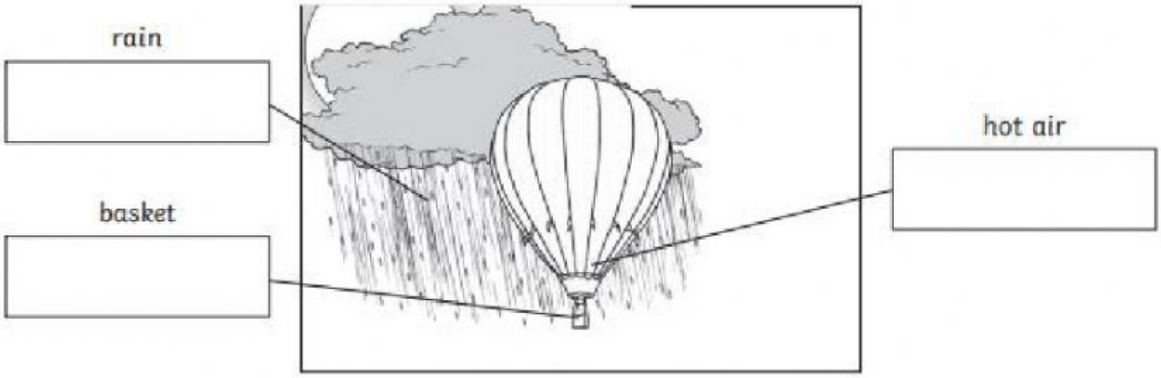

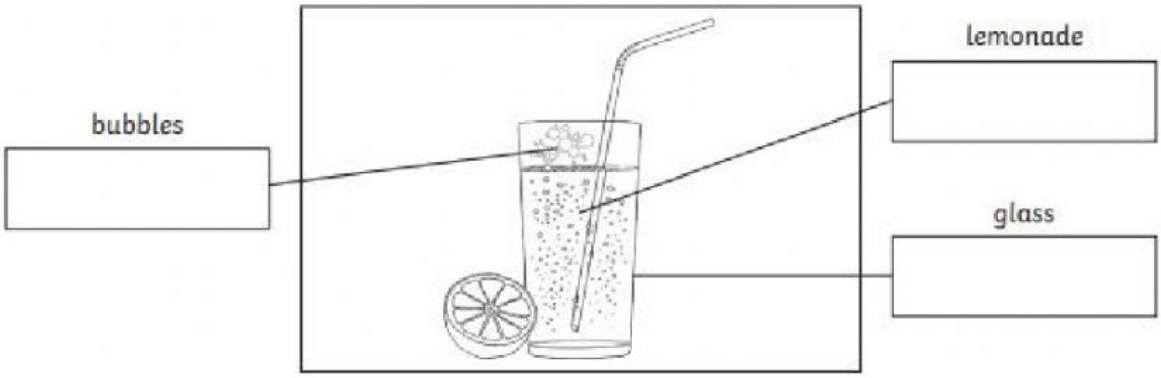

Look at the diagrams below. Write in each box whether the labelled part is a gas, a liquid or a solid.

LIVEWORKSHEETS

Solid, Liquid or Gas

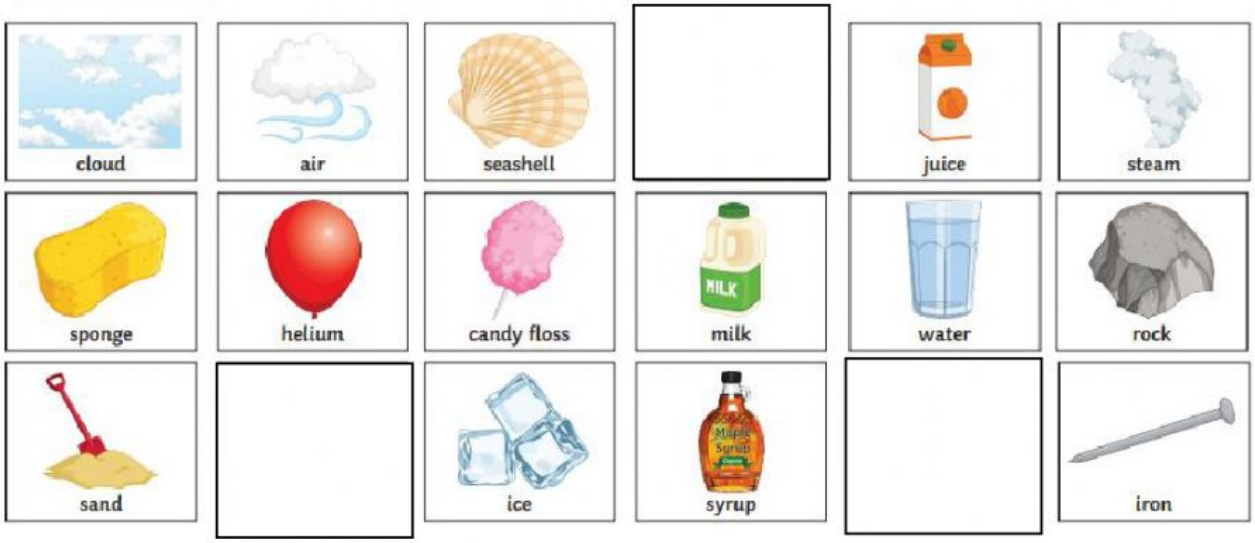

Solids		Liquids		Gases	

LIVEWORKSHEETS