I. Write renewable resource (or) non-renewable resource in the given table.

e.g.	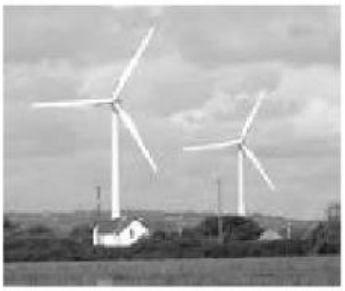	Air	Renewable resource
1.	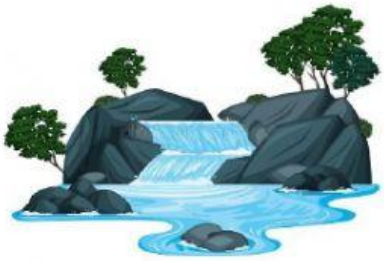	Water	
2.	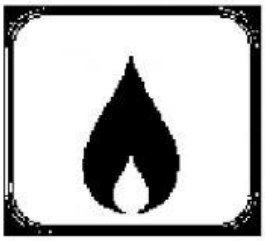	Natural gas	
3.	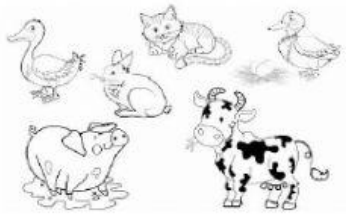	Animals	
4.	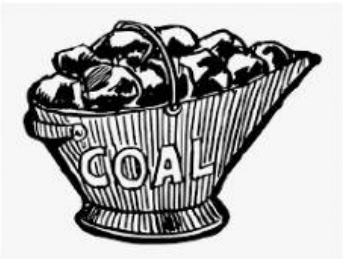	Coal	

LIVEWORKSHEETS

5.	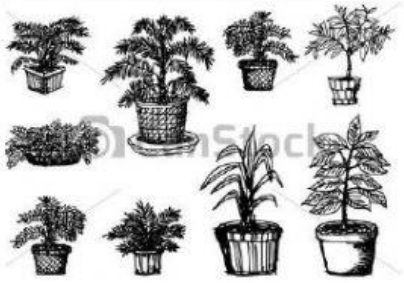	Plants	
6.	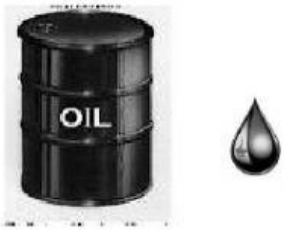	Oil	
7.	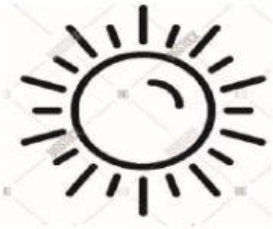	Sunlight	

II. The materials for all of the things shown in the pictures below came from the Earth. What kind of materials were they to start with? Choose the correct box.

No.	Items	Made from sand	Made from oil	Made from metal ores	Made from trees
1.	Newspapers 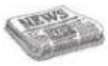				
2.	Plastic bags 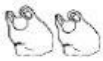				
3.	Cardboard 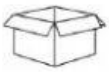				

LIVEWORKSHEETS

4.	Glass jars 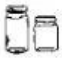				
5.	Plastic bottles 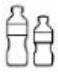				
6.	Food cans 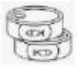				
7.	Glass bottles 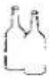				
8.	Magazines 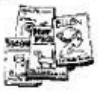				

LIVEWORKSHEETS