Name:_____ Class: _____

Identify the type of leaf veins below (Write **Netted Veins** or **Parallel Veins**)

| | | | |
|---|---|---|---|
| 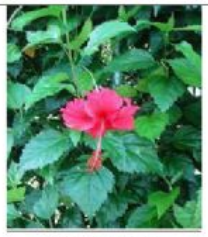 Hibiscus Plant | 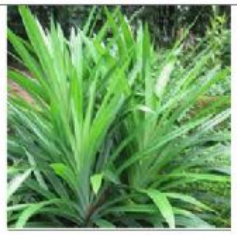 Pandan Plant | 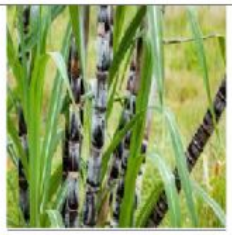 Sugarcane Plant | 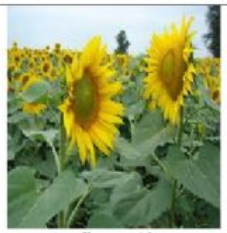 Sunflower Plant |
| | | | |
| 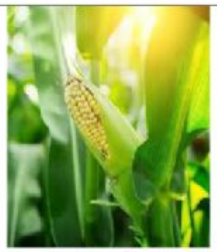 Maize Plant | 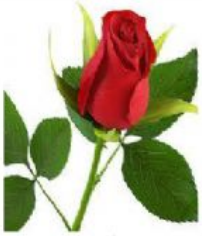 Rose Plant | 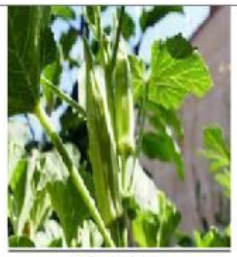 Okra Plant | 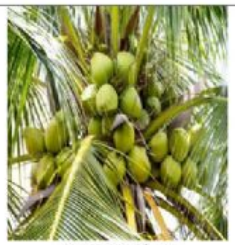 Coconut Plant |
| | | | |

LIVEWORKSHEETS