Name:_____ kg: _____ Students number: _____

Add the pictures.

1.

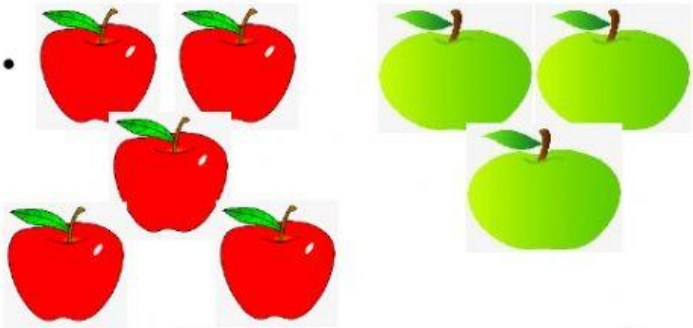

5 + 3 = ☐

2.

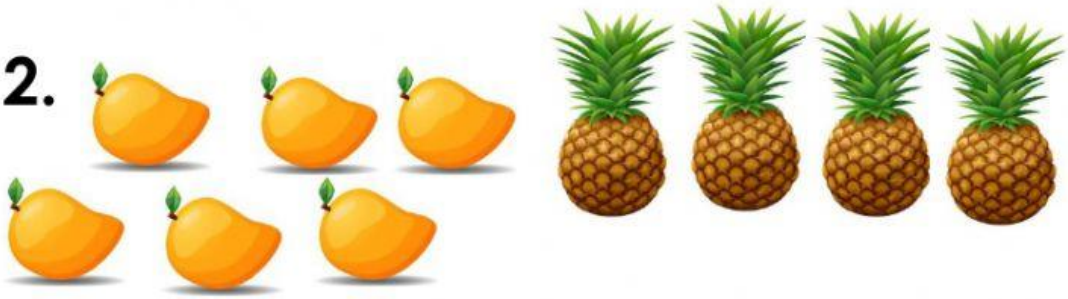

6 + 4 = ☐

3.

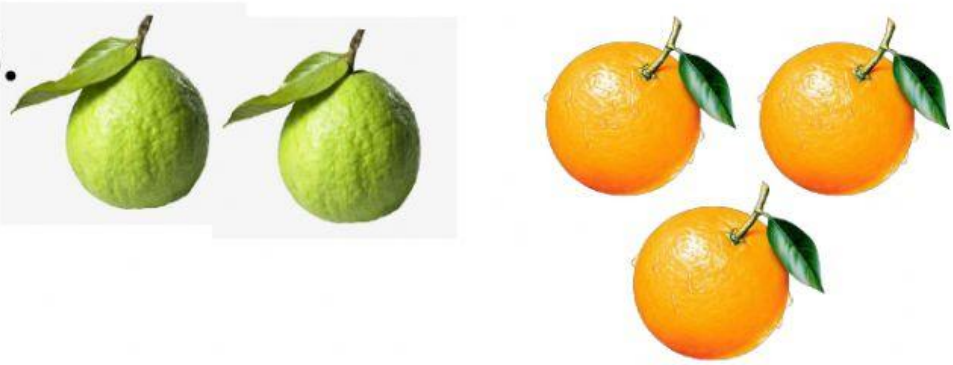

2 + 3 = ☐

LIVEWORKSHEETS