Division Models

Sheet 1

1)

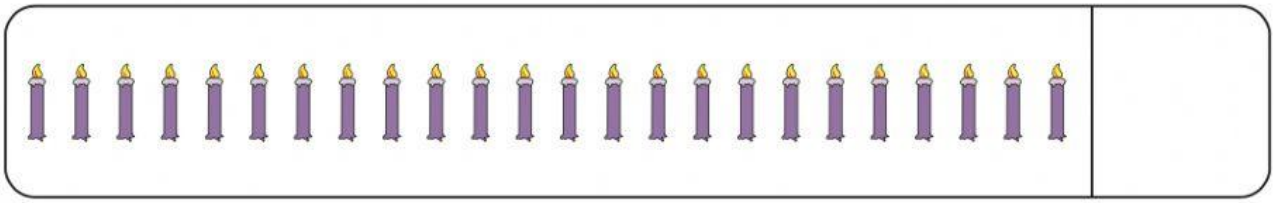

How many groups of 8?

2)

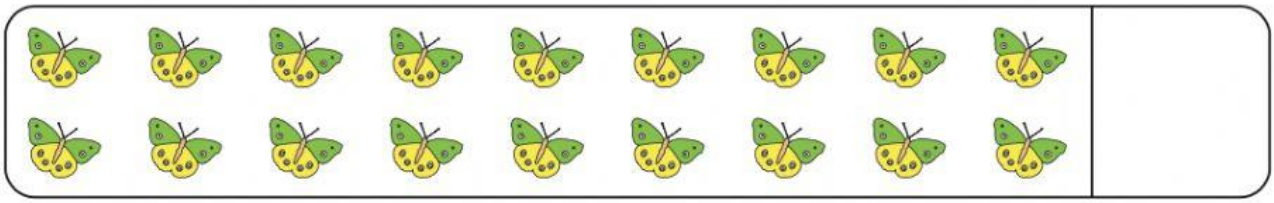

How many groups of 2?

3)

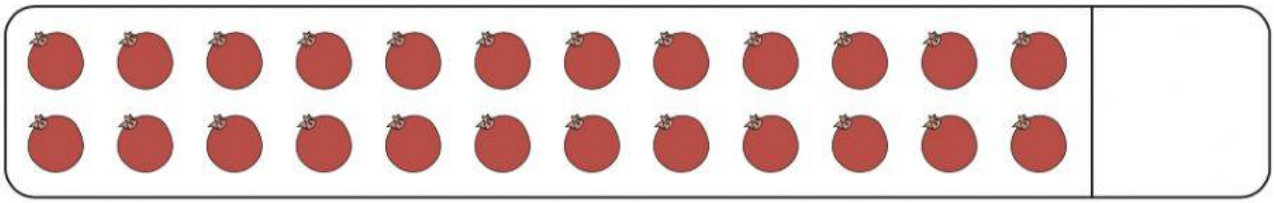

How many groups of 6?

4)

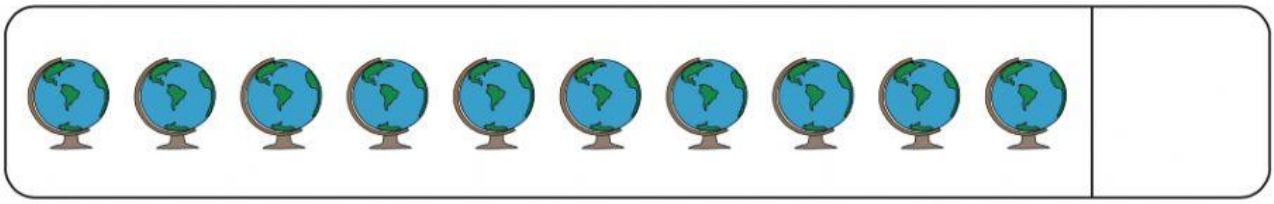

How many groups of 5?

5)

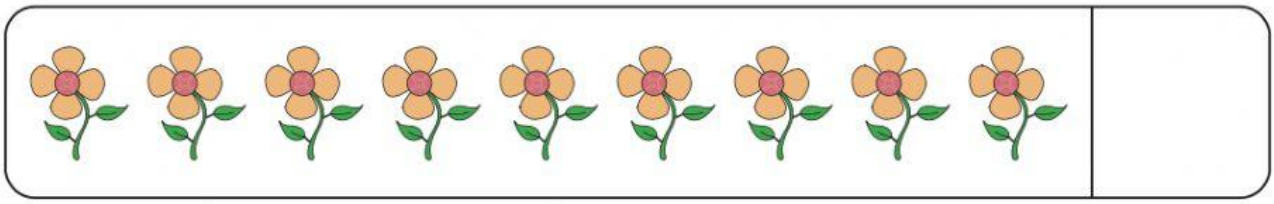

How many groups of 3?

6)

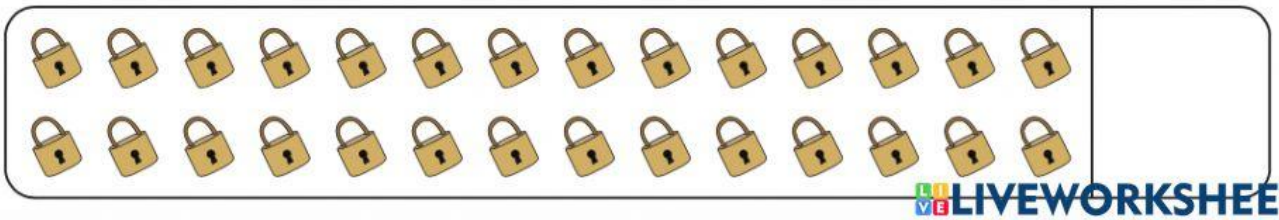

How many groups of 7?

LIVEWORKSHEETS