TELLING TIME

1.

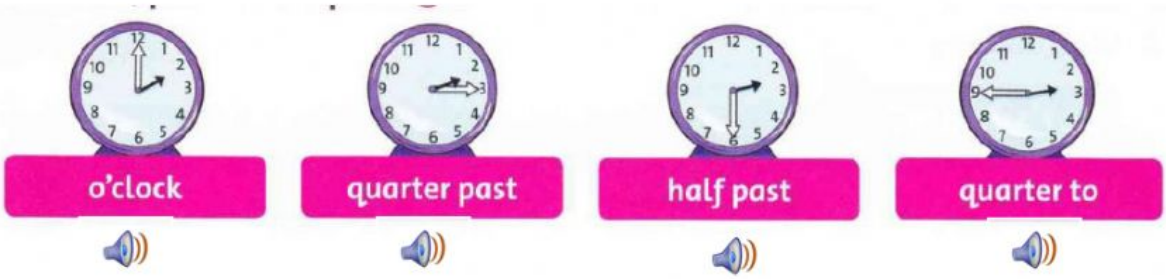

Listen and repeat

2.

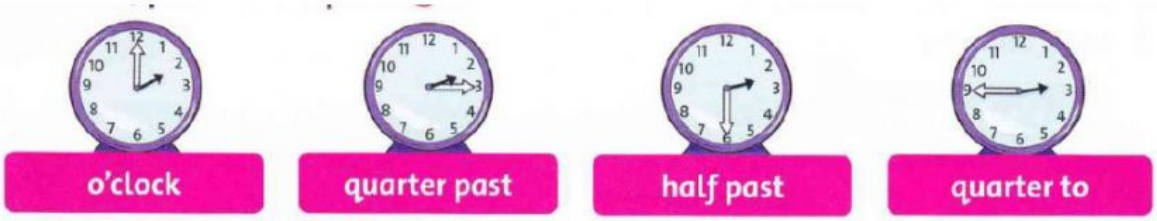

Let's read

3.

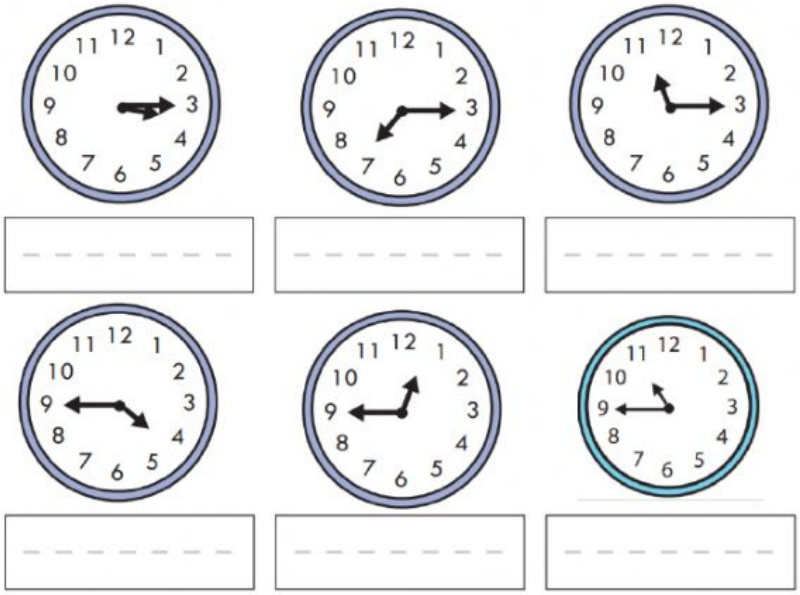

Drag and drop

A quarter past 7 | A quarter past 3 | A quarter past 11

A quarter to 5 | A quarter to 11 | A quarter past 1

LIVEWORKSHEETS

4.

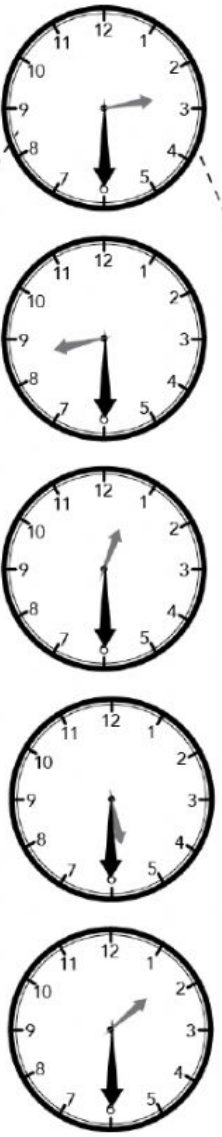

Telling **half past** time

Half past 8

Half past 2

Half past 5

Half past 12

Half past 1

12:30

8:30

2:30

1:30

5:30

LIVEWORKSHEETS