Write whether the following magnets will **ATTRACT** or **REPEL** each other.

1. 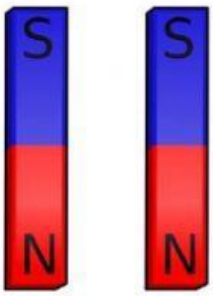	
2. 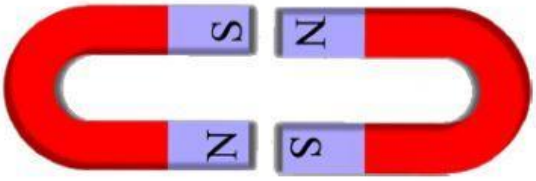	
3. 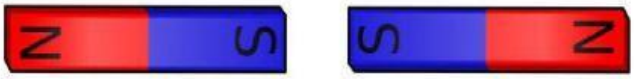	
4. 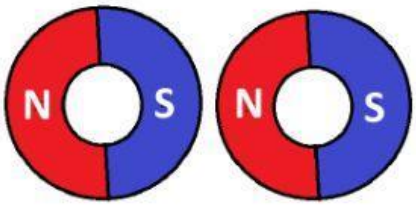	
5. 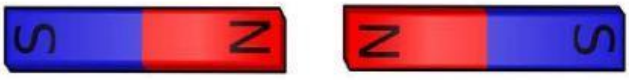	

LIVEWORKSHEETS