TOPICS : PARALLEL LINES AND PERPENDICULAR LINES

WRITE THE RIGHT LINE NAME (PARALLEL LINES OR PERPENDICULAR LINES)

a) 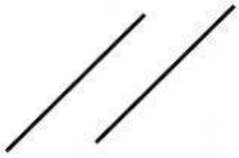	b) 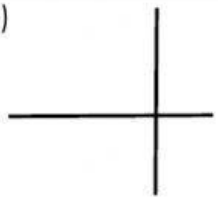	c) 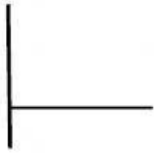

d) 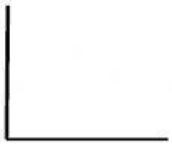	e) 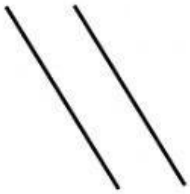	f) 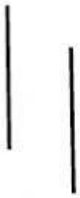

g) 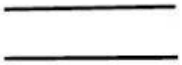	h) 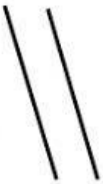	i) 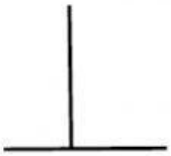

j) 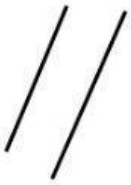	k) 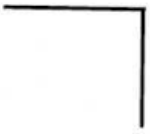	l) 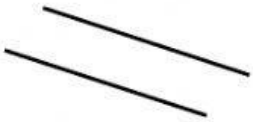

g) 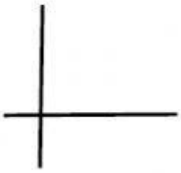	h) 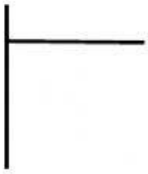	i) 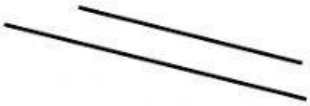

LIVEWORKSHEETS