

Name: _____ Class: _____ Date: _____

CHAPTER

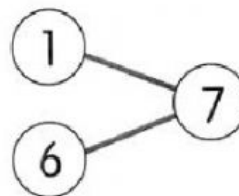
3

Addition Within 10

Practice 1 Ways To Add

- (1) Complete the number bonds.
Then fill in the blanks.

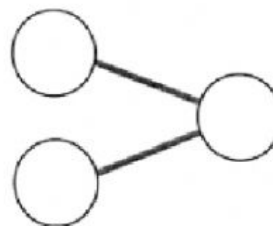

Example



$$1 + 6 = 7$$

$$6 + 1 = 7$$

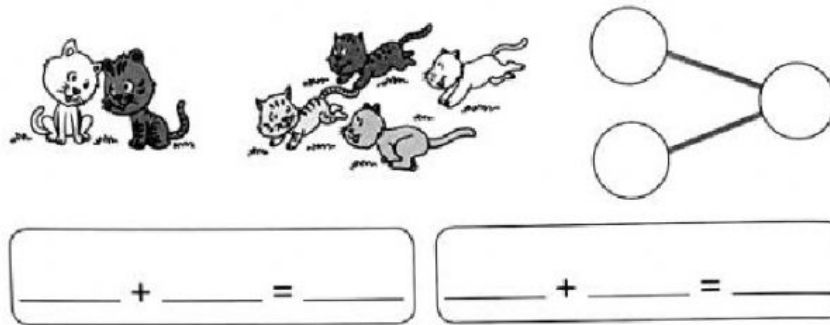
(a)



$$\underline{\quad} + \underline{\quad} = \underline{\quad}$$

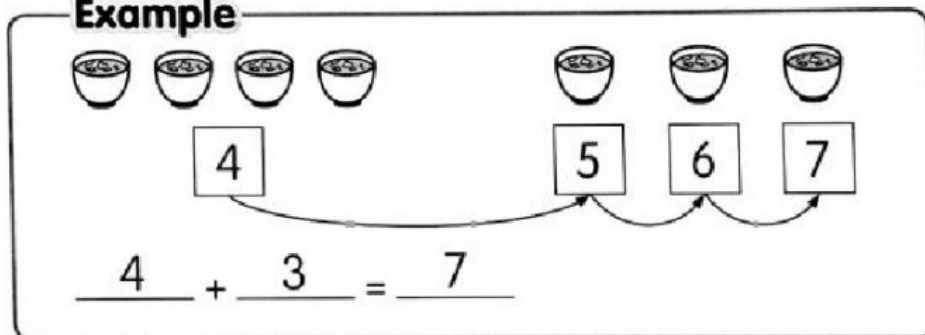
$$\underline{\quad} + \underline{\quad} = \underline{\quad}$$

(b)




- (2) Add.
Count on from the greater number.

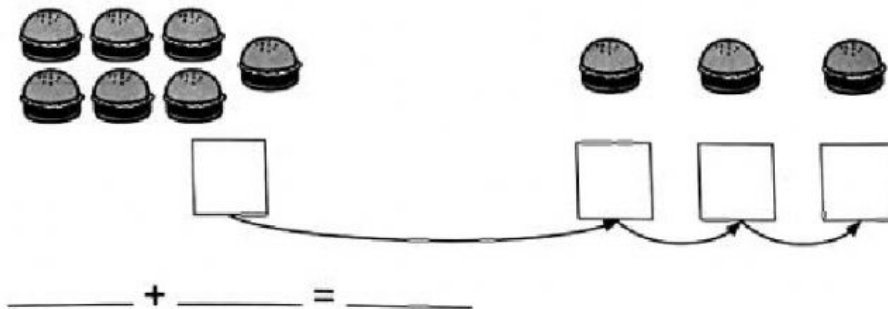
Example



(a)

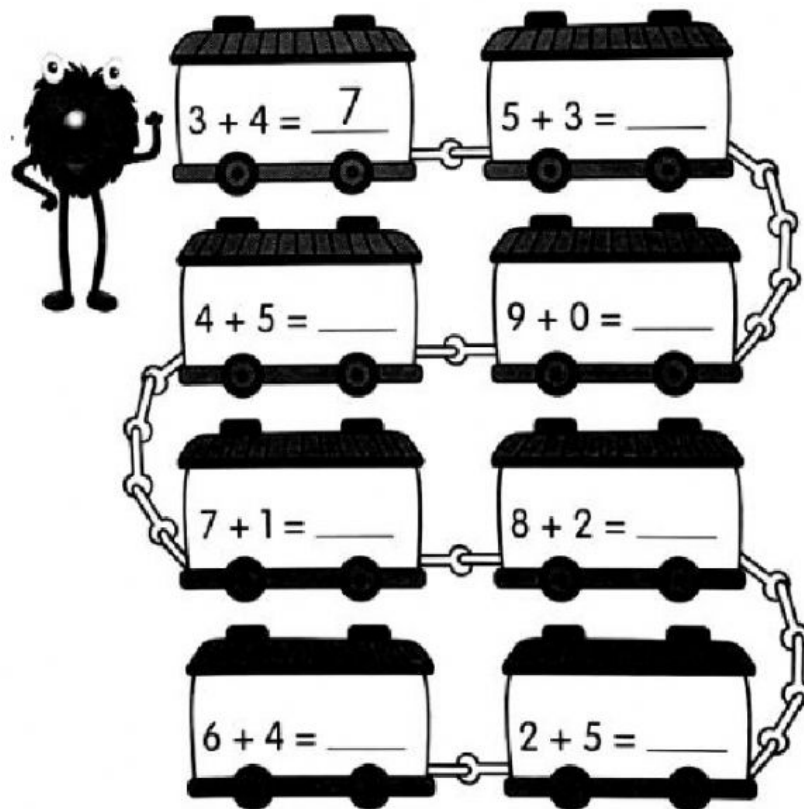


(b)



(3) Add.

If your answer is	Colour
7	blue
8	green
9	orange
10	red



- (4) A ball falls into the number machine.
Which ball is it?
Write the correct number on the ball below.

