Exercise.

1.

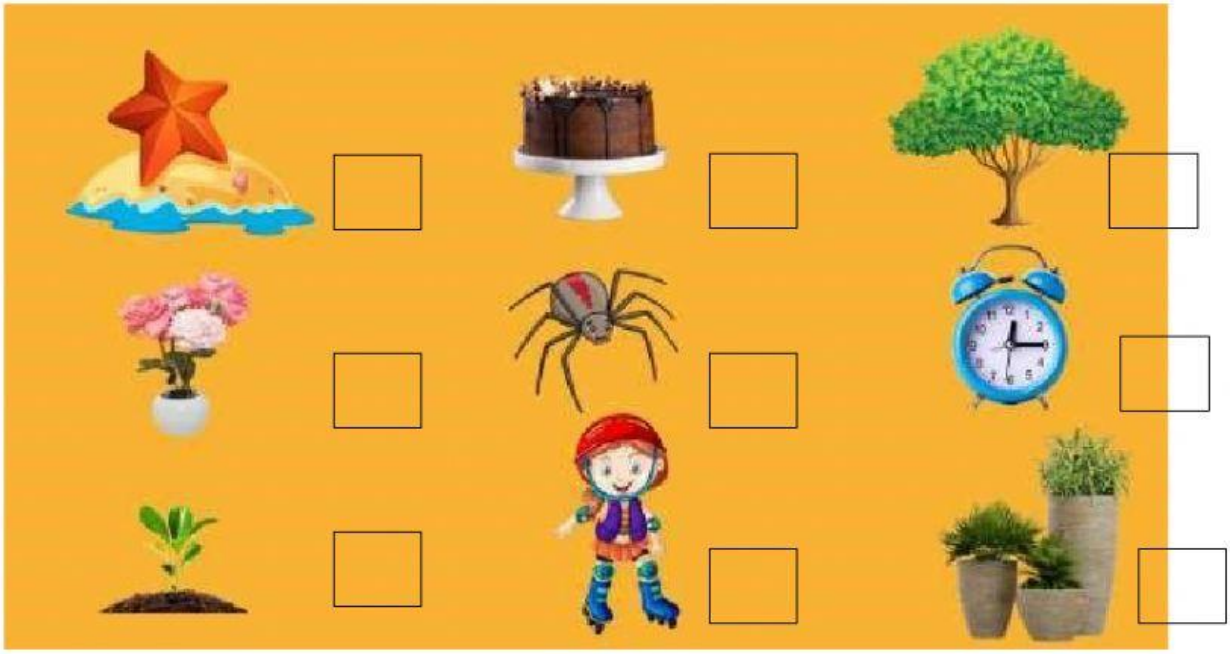

Which of these pictures are plants? Tick (/) the pictures.

2.

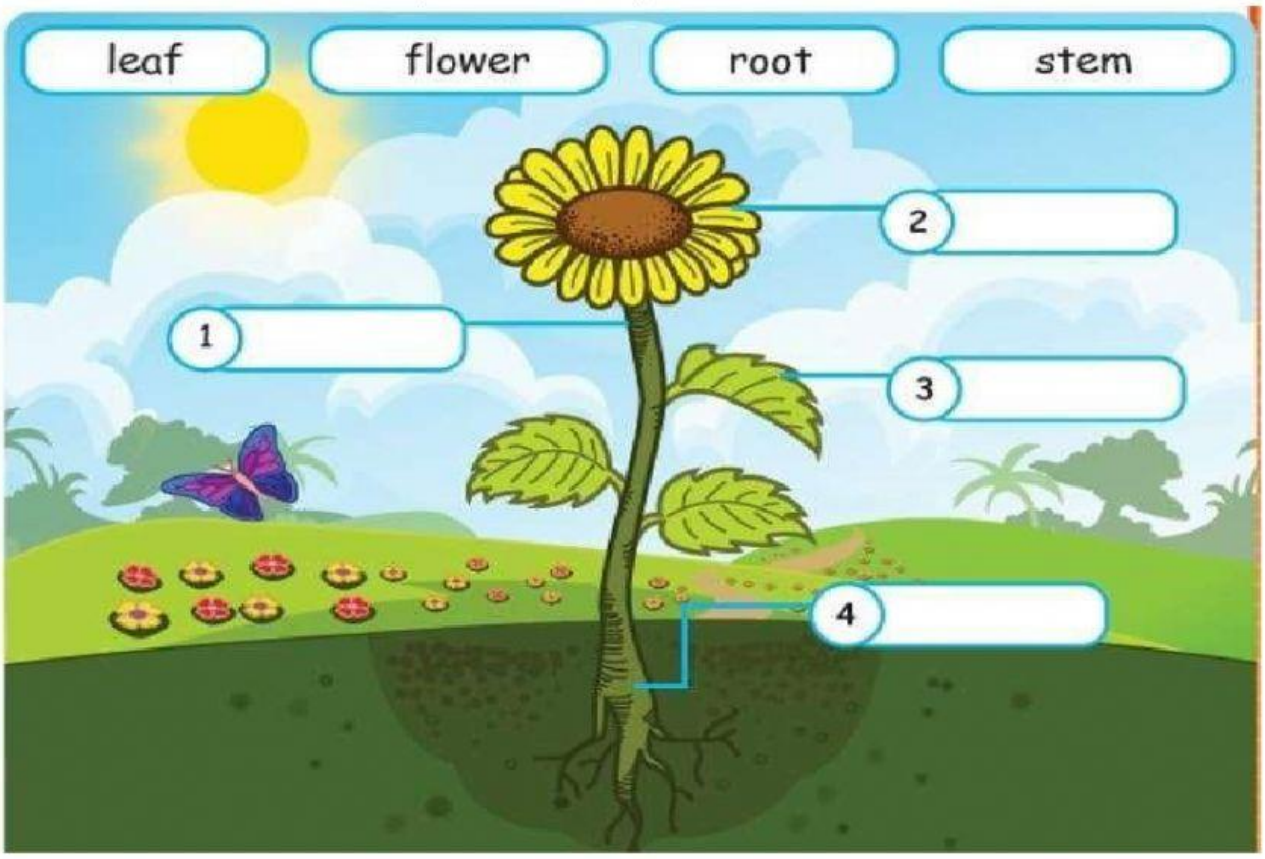

Label different parts of plant.

LIVEWORKSHEETS

3.

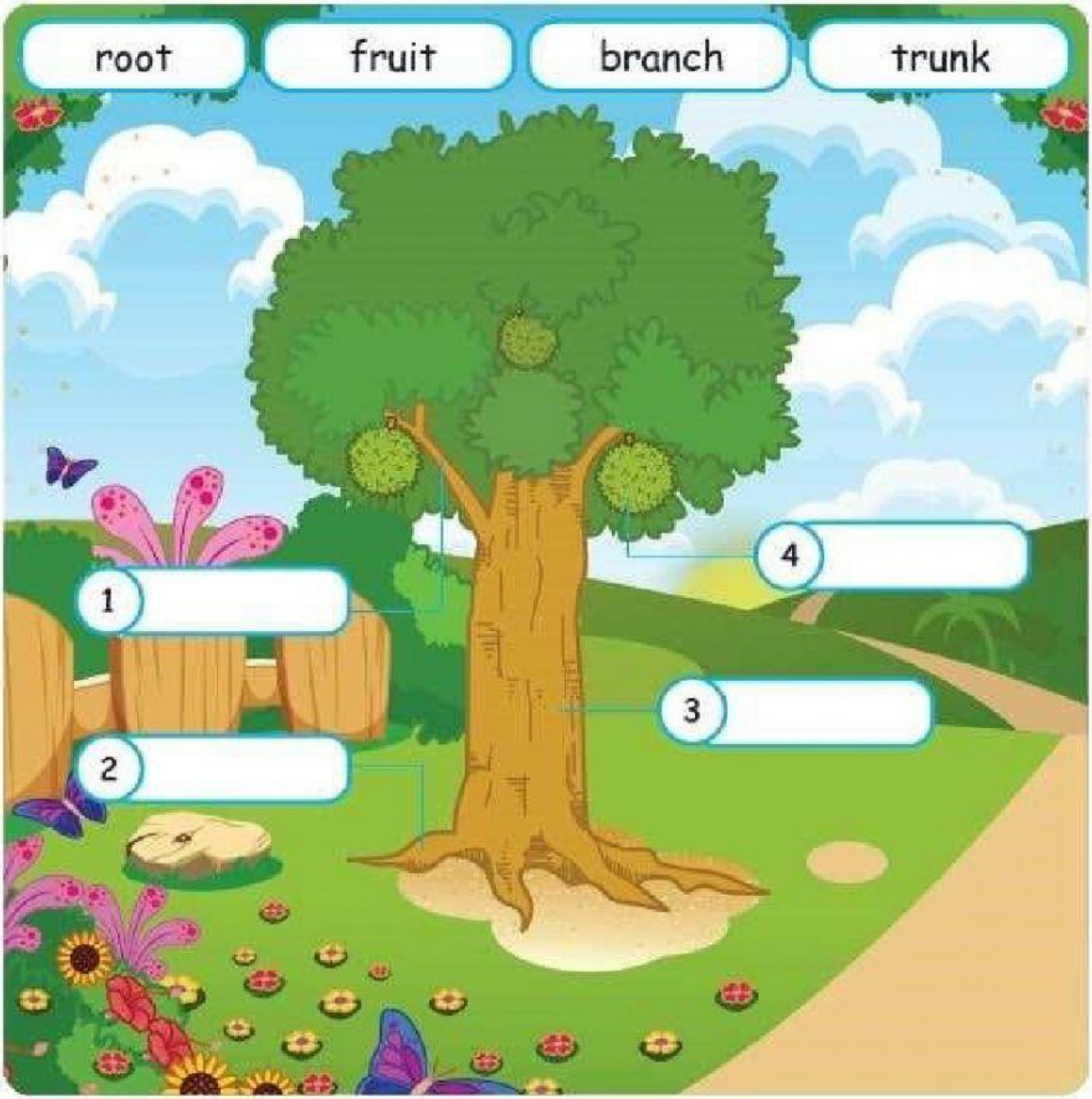

Label parts of plant.

LIVEWORKSHEETS

4. Plants, like all living things have basic needs. What are the basic needs of a plant? Tick at the correct pictures.

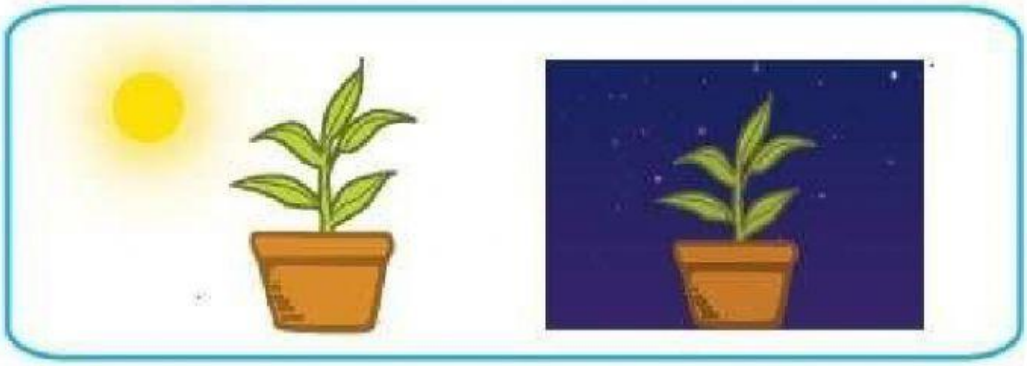

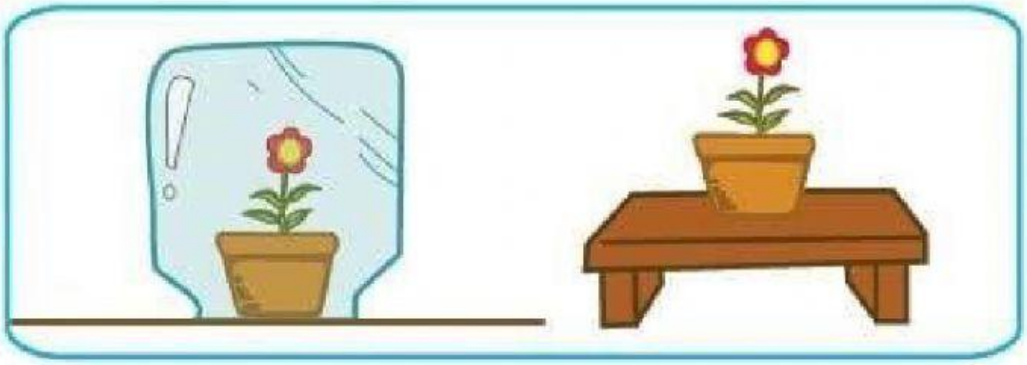

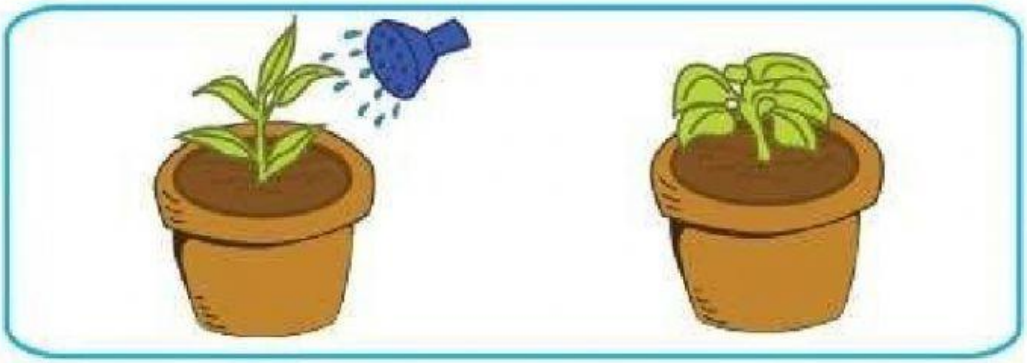

LIVEWORKSHEETS

5. Where did the plants grow?

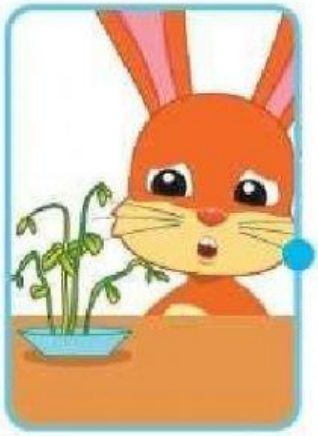

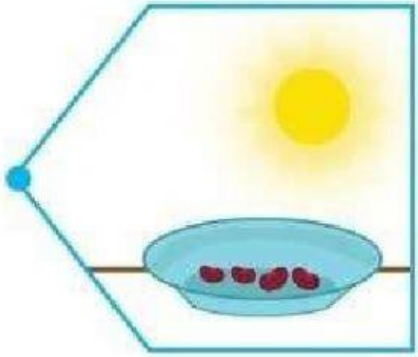

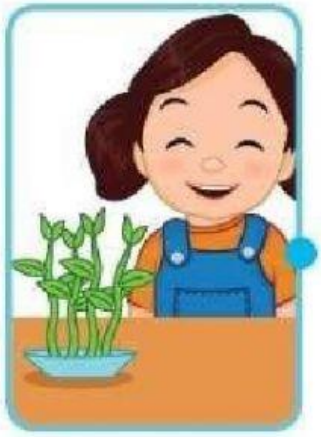

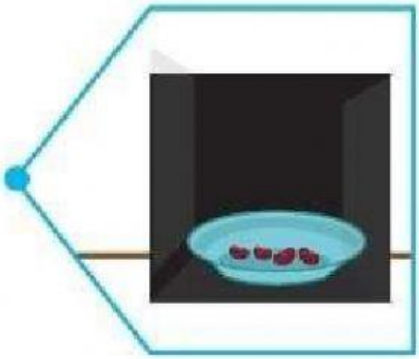

6. What are the basic needs of a plant?

- ☐ 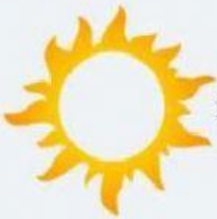 Sun
- ☐ 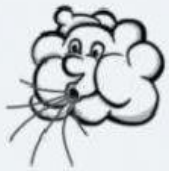 Air
- ☐ 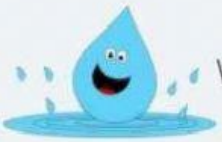 Water
- ☐ 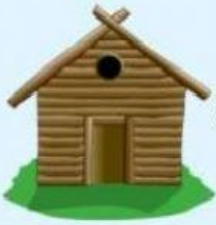 Shelter

LIVEWORKSHEETS

7. Which conditions are suitable for the plant to live?

- ☐ 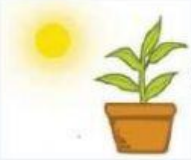 With sunlight
- ☐ 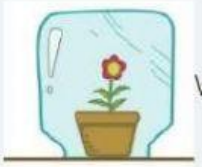 Without air
- ☐ 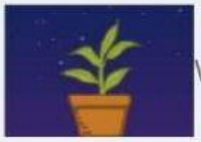 Without sunlight
- ☐ 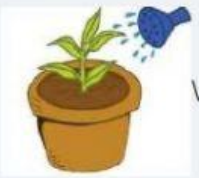 With water

8.

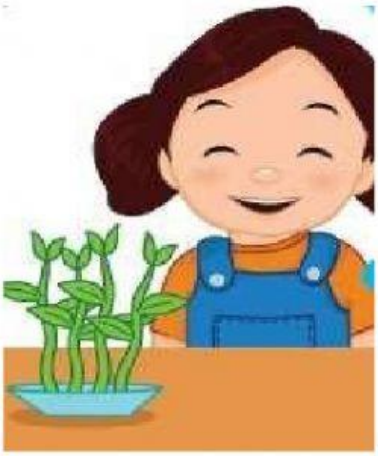

Where did Piper grow the seeds?

- ○ 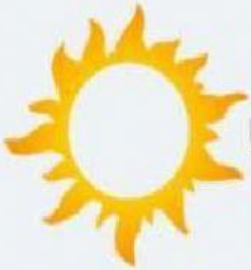 Under the sun
- ○ 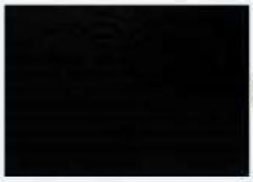 In the dark

LIVEWORKSHEETS

9. Match the words to the correct parts of the plant. Write the answer in the blank box.

Flowers | Roots | Leaves | Fruit

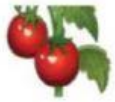	
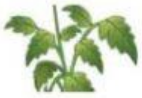	
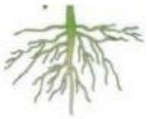	
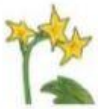	

10. What do you think will happen to the plant if we try to grow them without sunlight?

○ 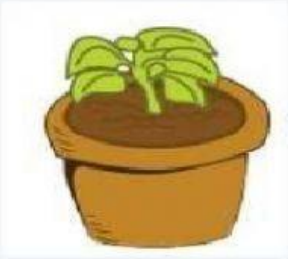 Wilt

○ 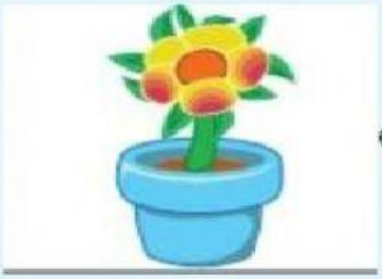 Grow healthily

LIVEWORKSHEETS