Arahan: Pilih ayat matematik yang betul berdasarkan gambar.

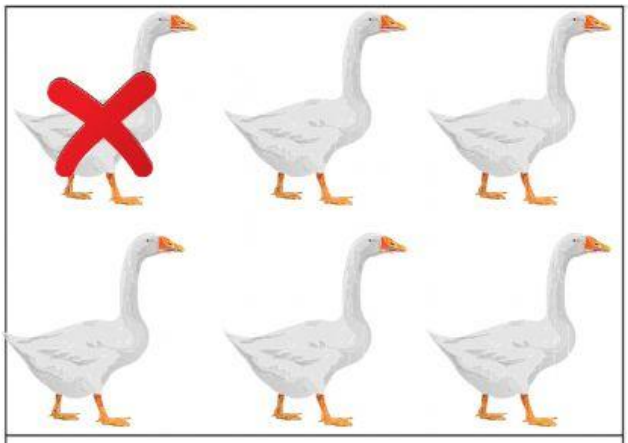

7 - 5 = 1
6 - 5 = 1

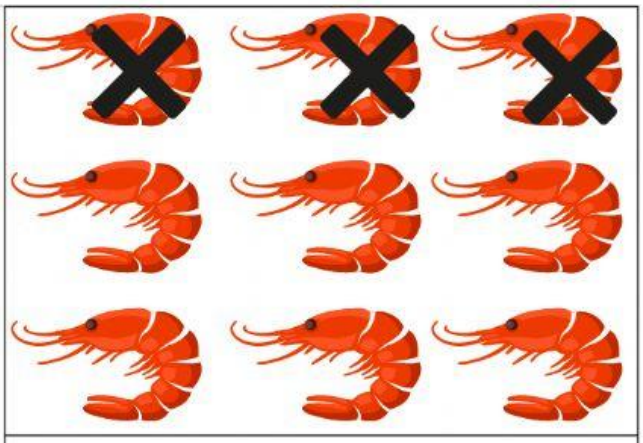

9 - 3 = 6
9 - 4 = 6

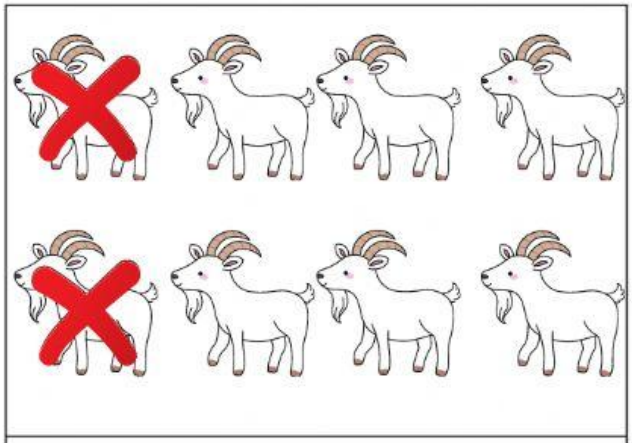

8 - 2 = 6
8 - 2 = 3

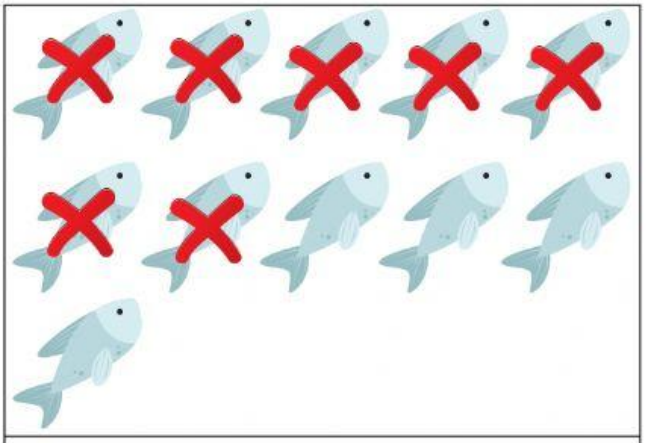

9 - 7 = 3
11 - 7 = 4

LIVEWORKSHEETS