Applied Practice

Label the cups below; **empty, half full or full**.

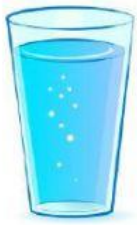	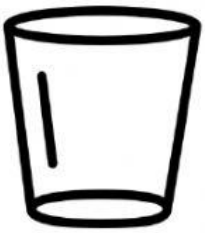	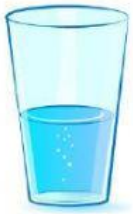

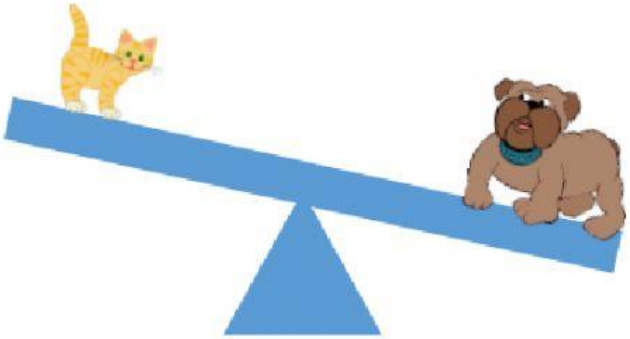

Identify which is heavier or lighter – read the questions **carefully**:

Who is heavier the dog or the cat?

Who is lighter the fox or the horse?

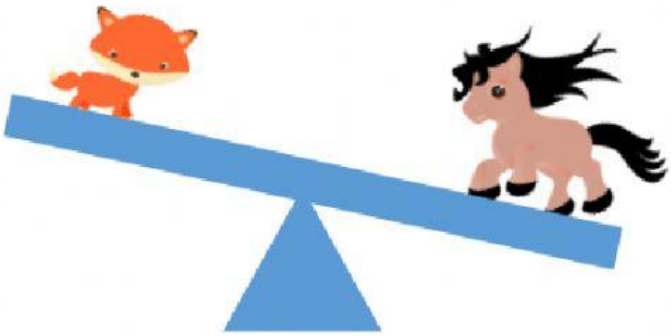

LIVEWORKSHEETS

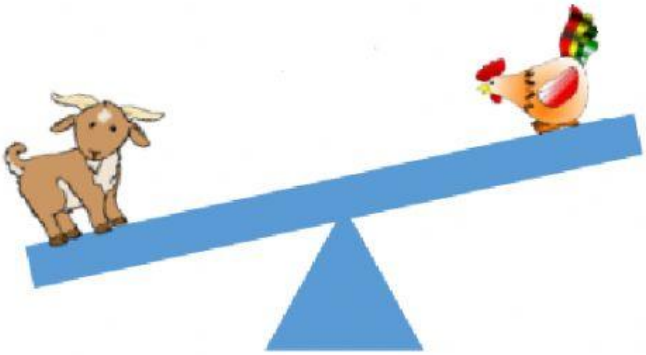

Who is heavier the chicken or the goat?

Identify the missing number below:

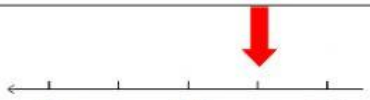	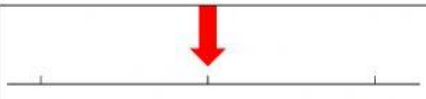	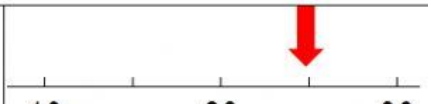

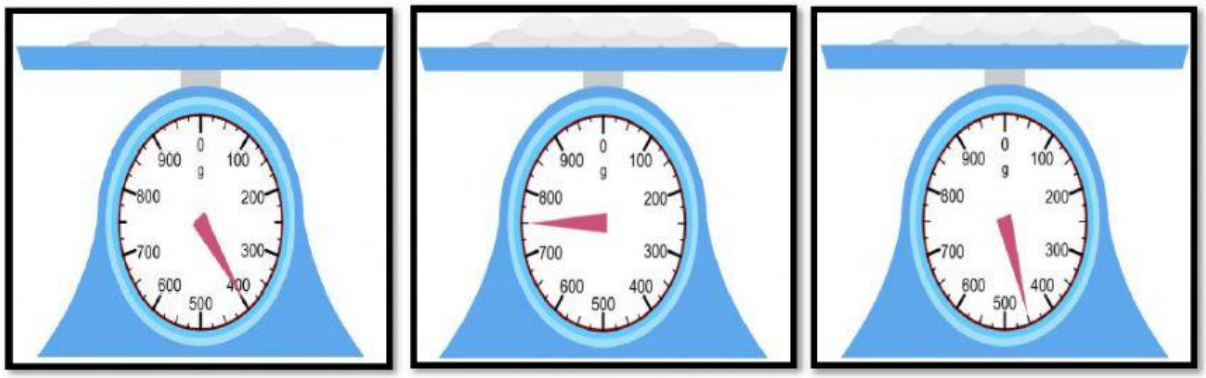

Put these scales in order from lightest to heaviest:

Lightest		Heaviest

LIVEWORKSHEETS