TELLING THE TIME - QUARTER TO SHEET 1

Write the correct time underneath each clock. The first one has been done for you.

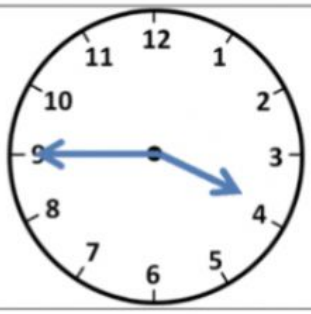	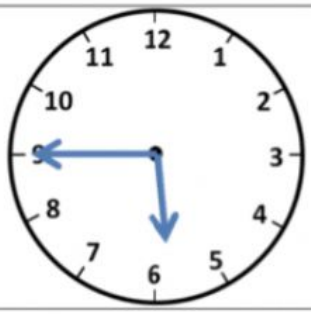	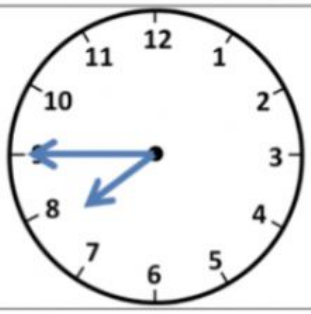
Quarter to 4	Quarter to ___	Quarter to ___
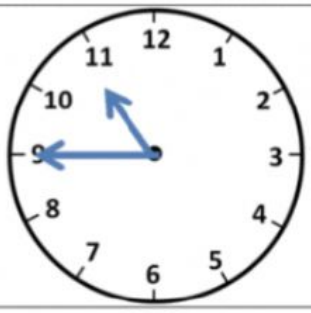	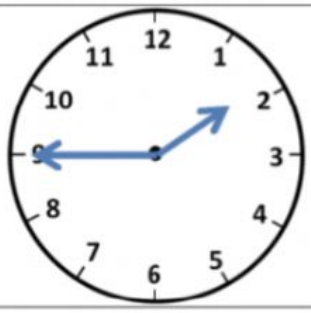	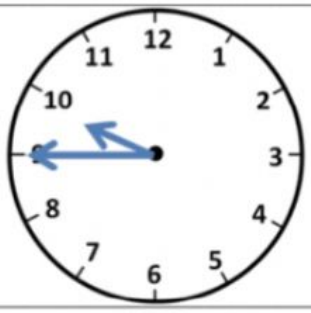
Quarter to ___	Quarter to ___	Quarter to ___
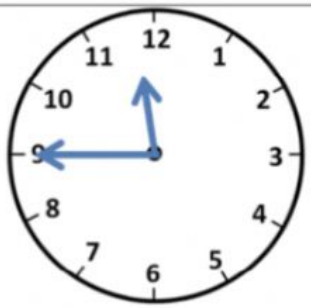	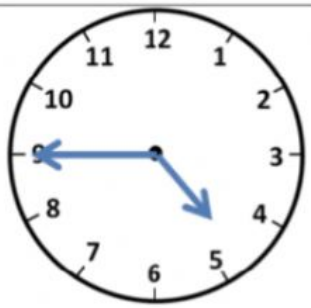	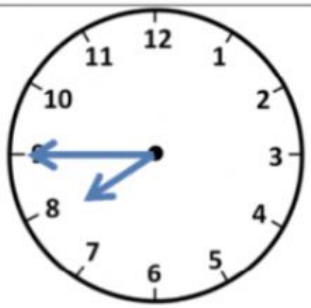
Quarter to ___	Quarter to ___	Quarter to ___

LIVEWORKSHEETS