Name: _____ Class: _____ Date: _____

Practice 3 Making Number Patterns

(1) What is 1 more?
Write the number.

(a) 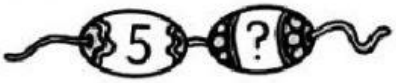

_____

(b) 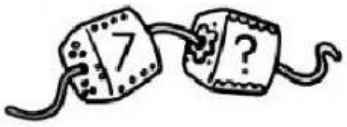

_____

(c) 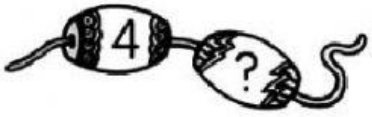

_____

(2) What is 1 less?
Write the number.

(a) 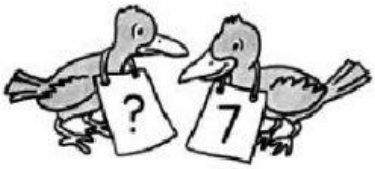

_____

(b) 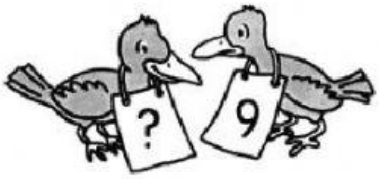

_____

(c) 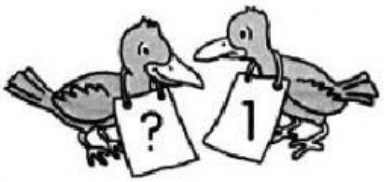

_____

LIVEWORKSHEETS

(3)

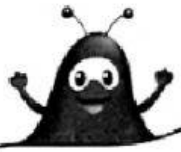

Fill in the blanks.

(a) 1 more than 1 is _____.

(b) 1 more than 8 is _____.

(c) 1 less than 7 is _____.

(d) 1 less than 9 is _____.

(e) _____ is 1 more than 3.

(f) _____ is 1 more than 6.

(g) _____ is 1 less than 4.

(h) _____ is 1 less than 8.

(i) 1 more than 9 is _____.

(j) 1 less than 6 is _____.

LIVEWORKSHEETS

(4) What comes next in each pattern?
Write the number.

(a)

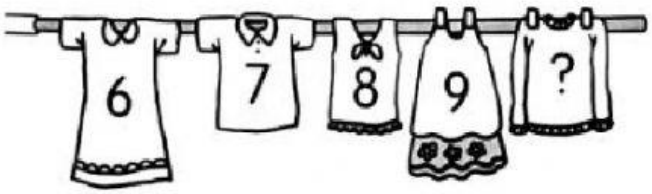

_____

(b)

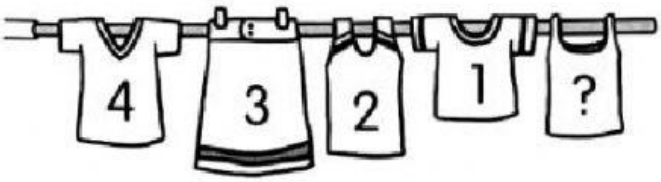

_____

(c)

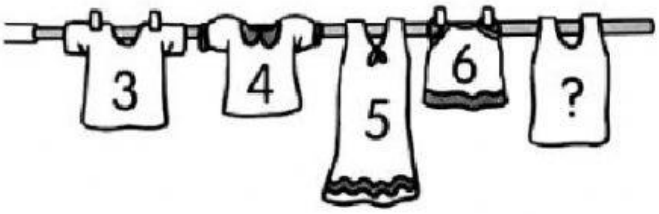

_____

* (5) Complete each number pattern.

(a)

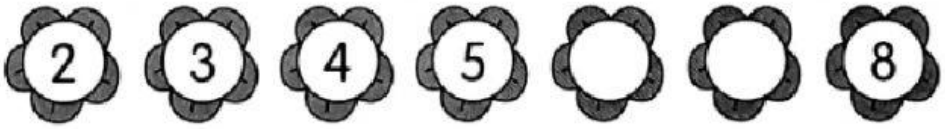

(b)

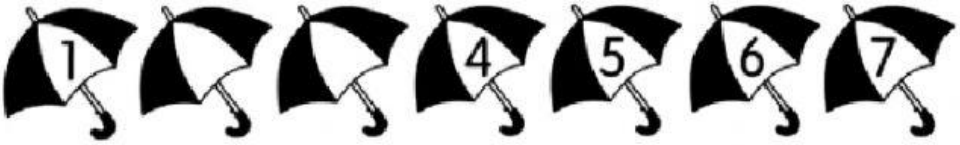

LIVEWORKSHEETS