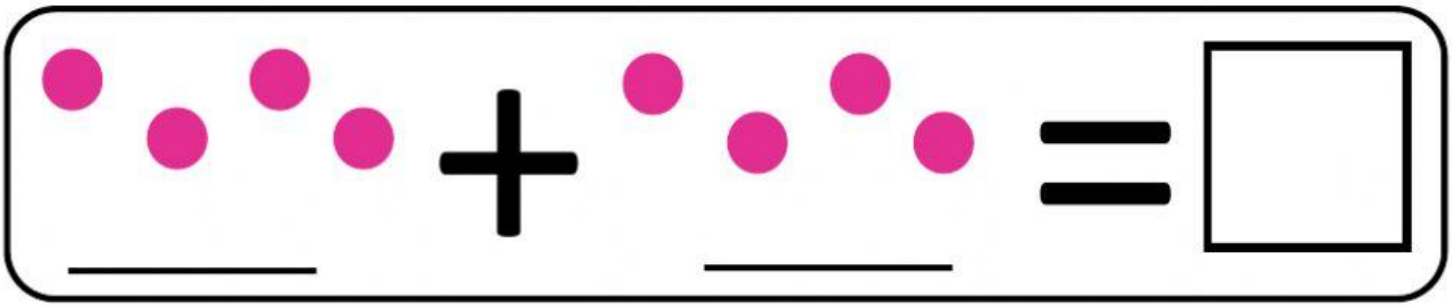

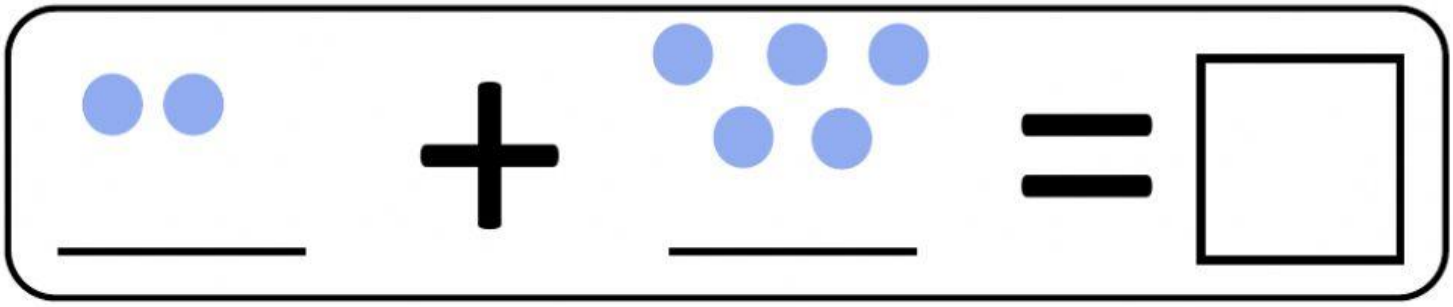

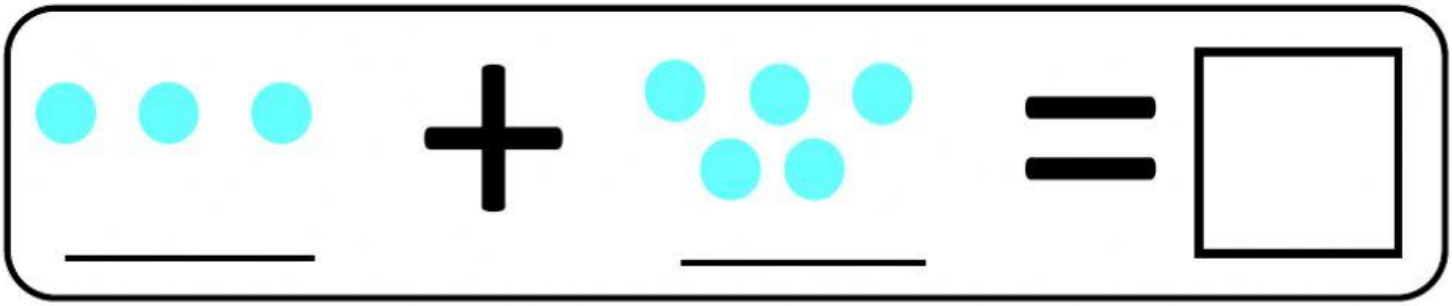

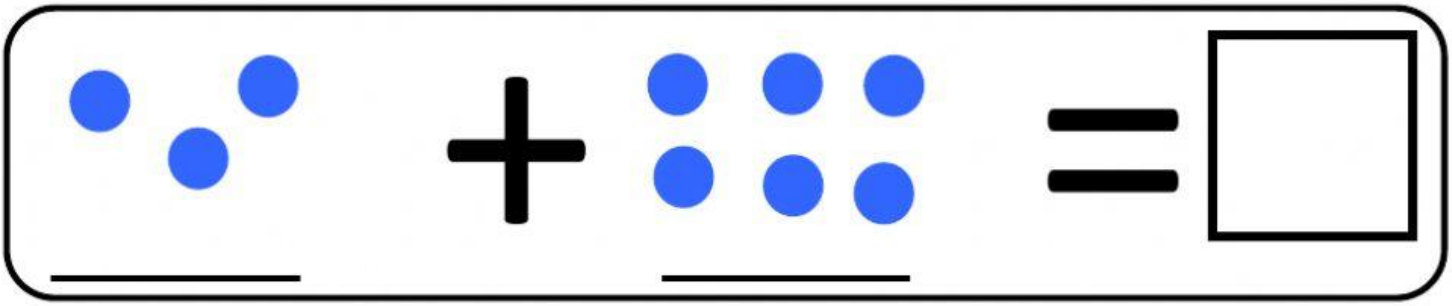

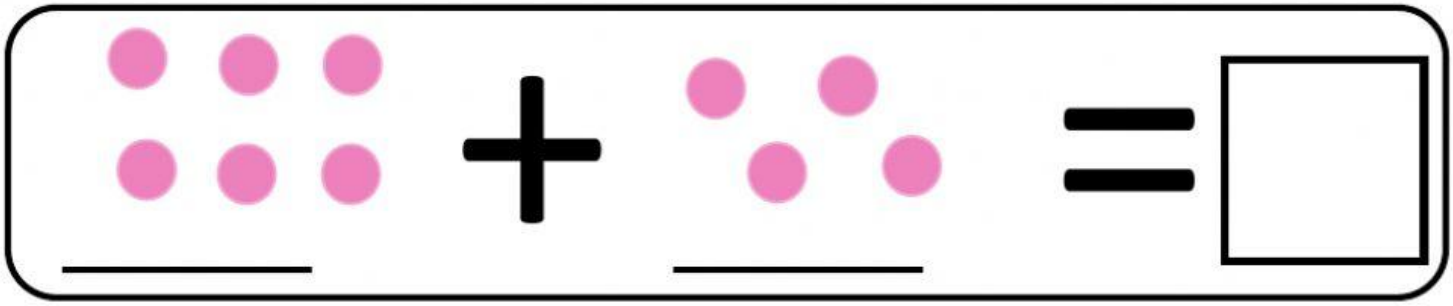

Miss Yeraldin Soto R.

Vamos a Sumar!

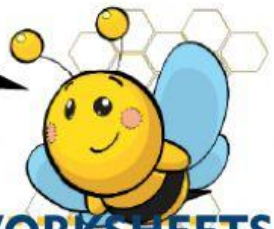

LIVEWORKSHEETS

Realiza las siguientes sumas.

3 + 2 = ☐

1 + 5 = ☐

2 + 2 = ☐

3 + 5 = ☐

4 + 3 = ☐

6 + 1 = ☐

5 + 2 = ☐

7 + 2 = ☐

5 + 3 = ☐

8 + 2 = ☐

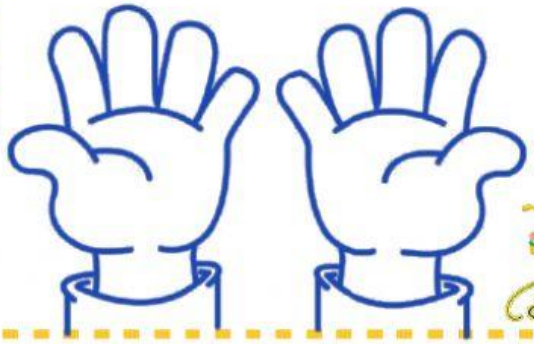

Miss Yeraldin Soto R.

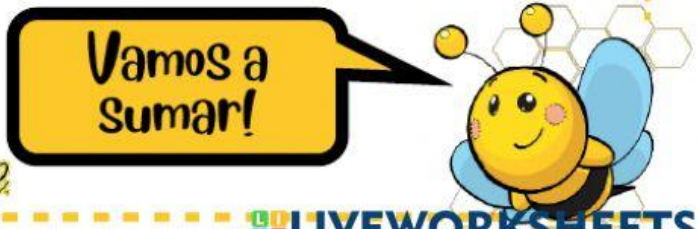

LIVEWORKSHEETS