Your Name ……

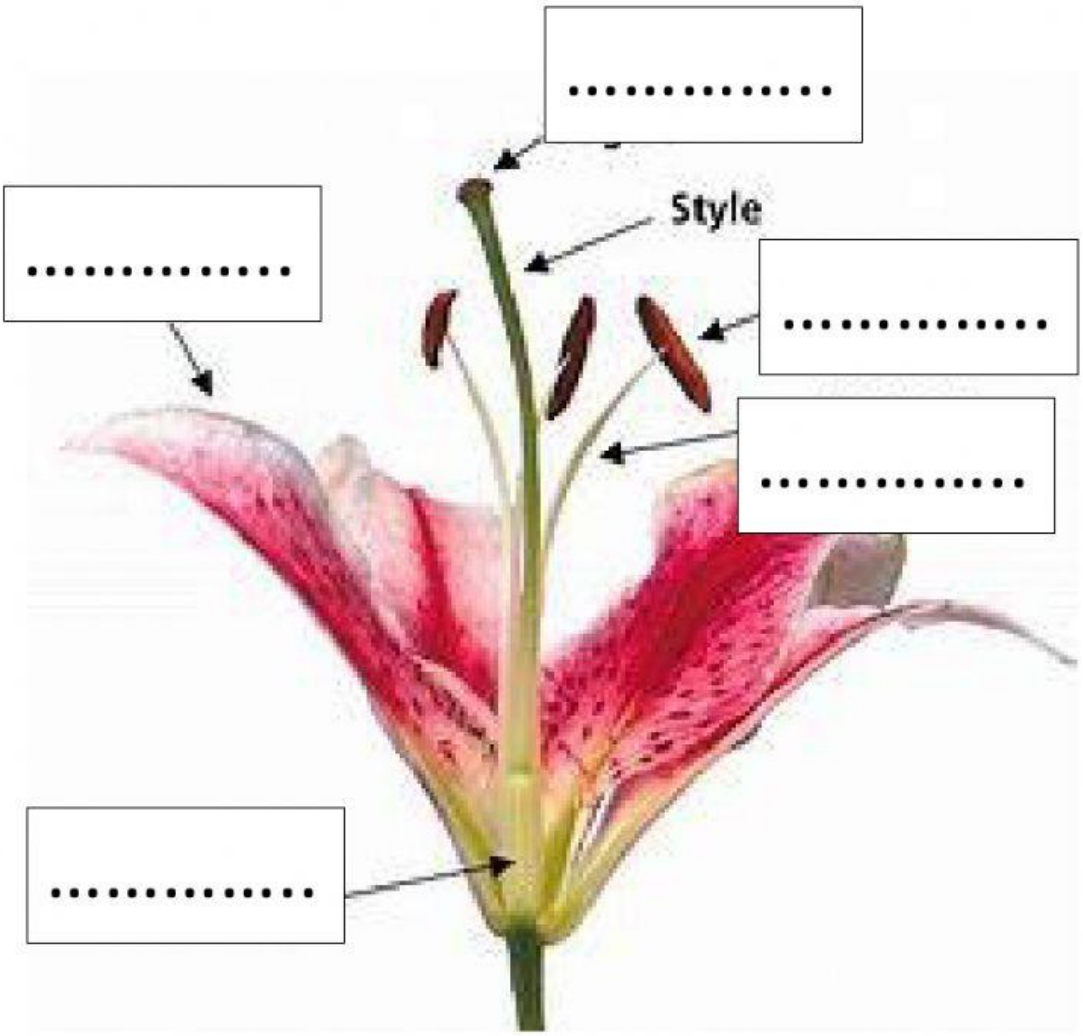

Set correct part of the flower. Drag and place in blank place

petals

ovary

stigma

anther

stamen

LIVEWORKSHEETS

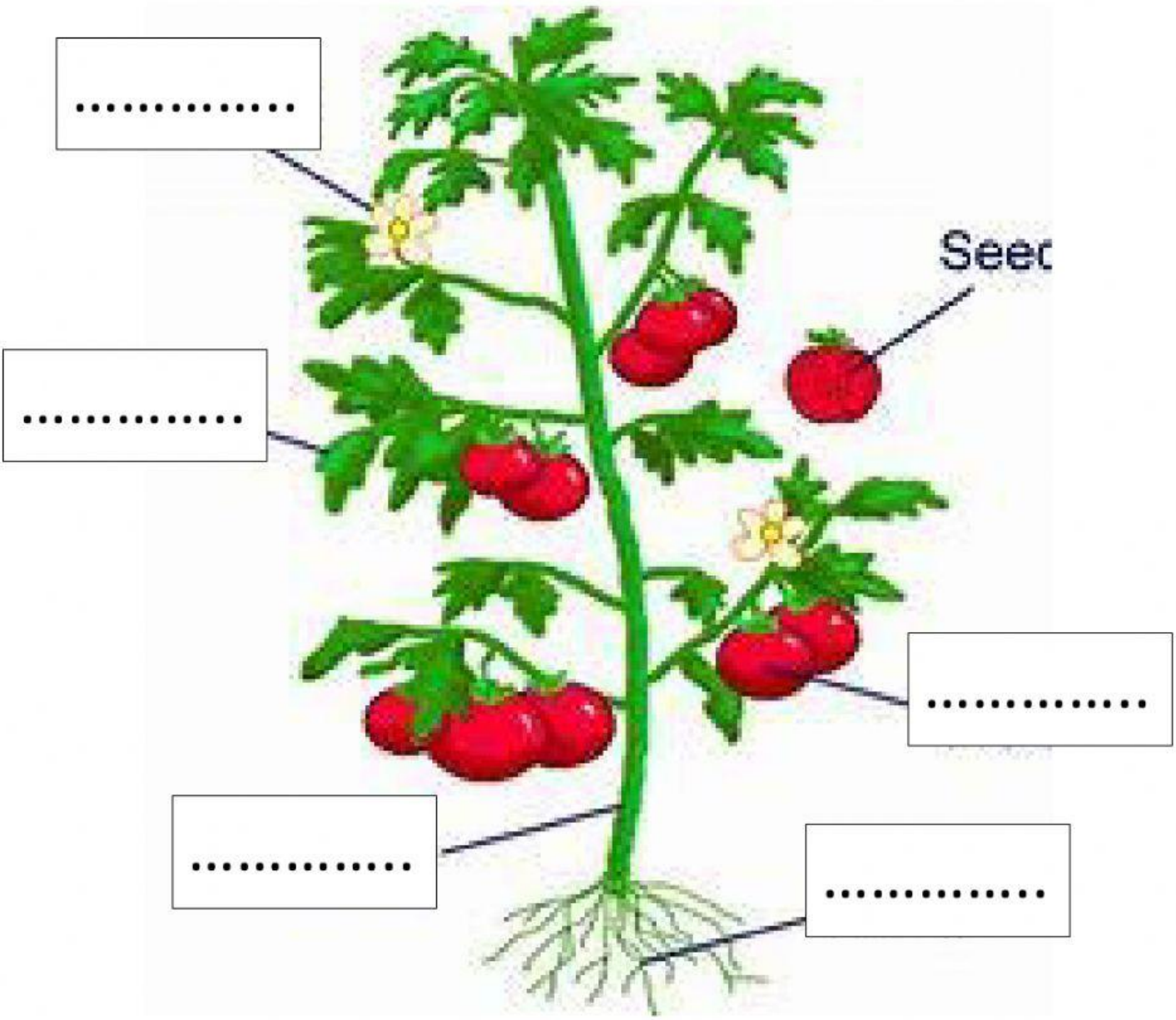

Set correct part of the plan. Drag and place in blank place

flower | leaf | fruit | stem | root

LIVEWORKSHEETS

Set the dichotomous key

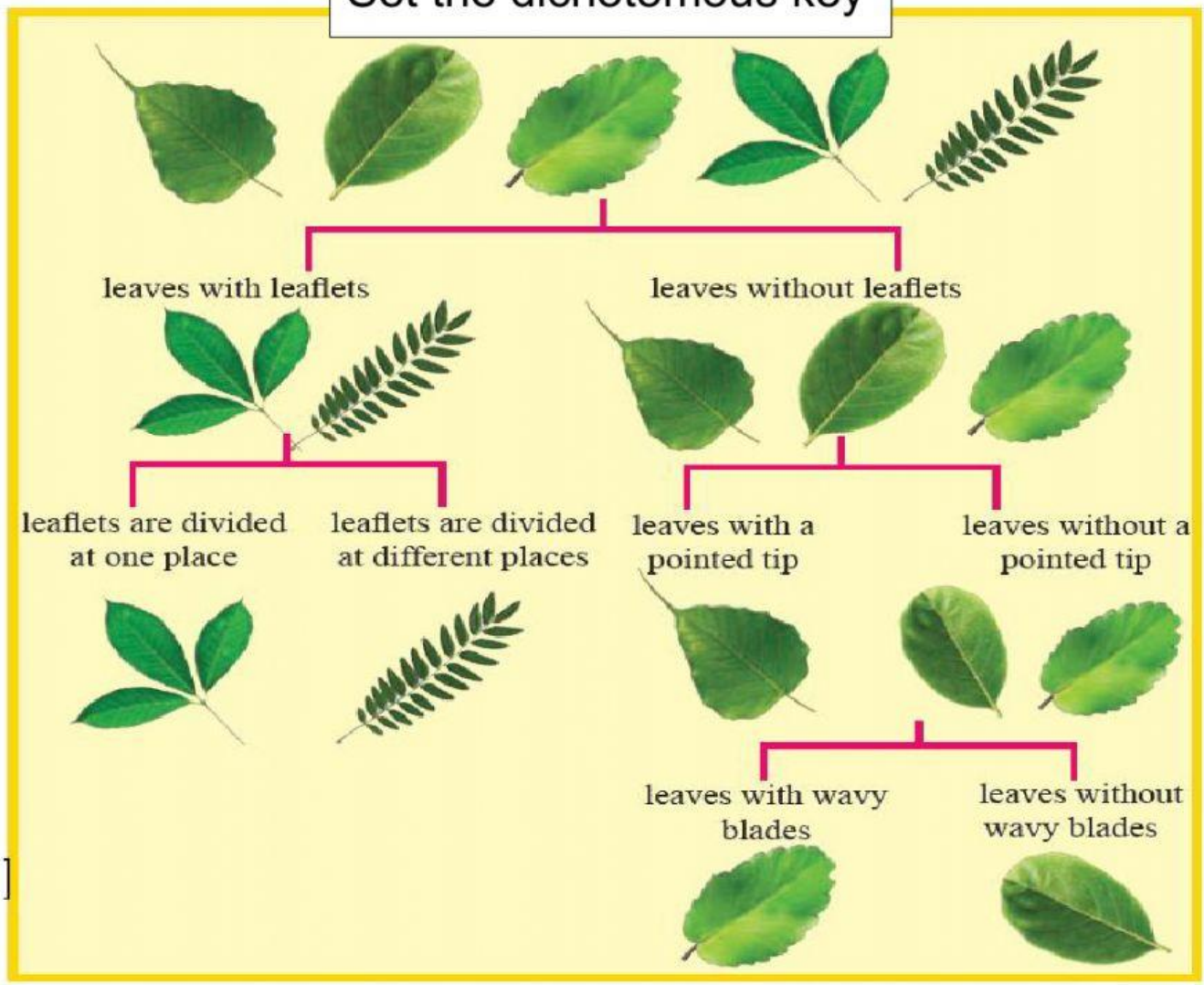

leaves with leaflets

leaves without leaflets

leaflets are divided at one place

leaflets are divided at different places

leaves with a pointed tip

leaves without a pointed tip

leaves with wavy blades

leaves without wavy blades

LIVEWORKSHEETS

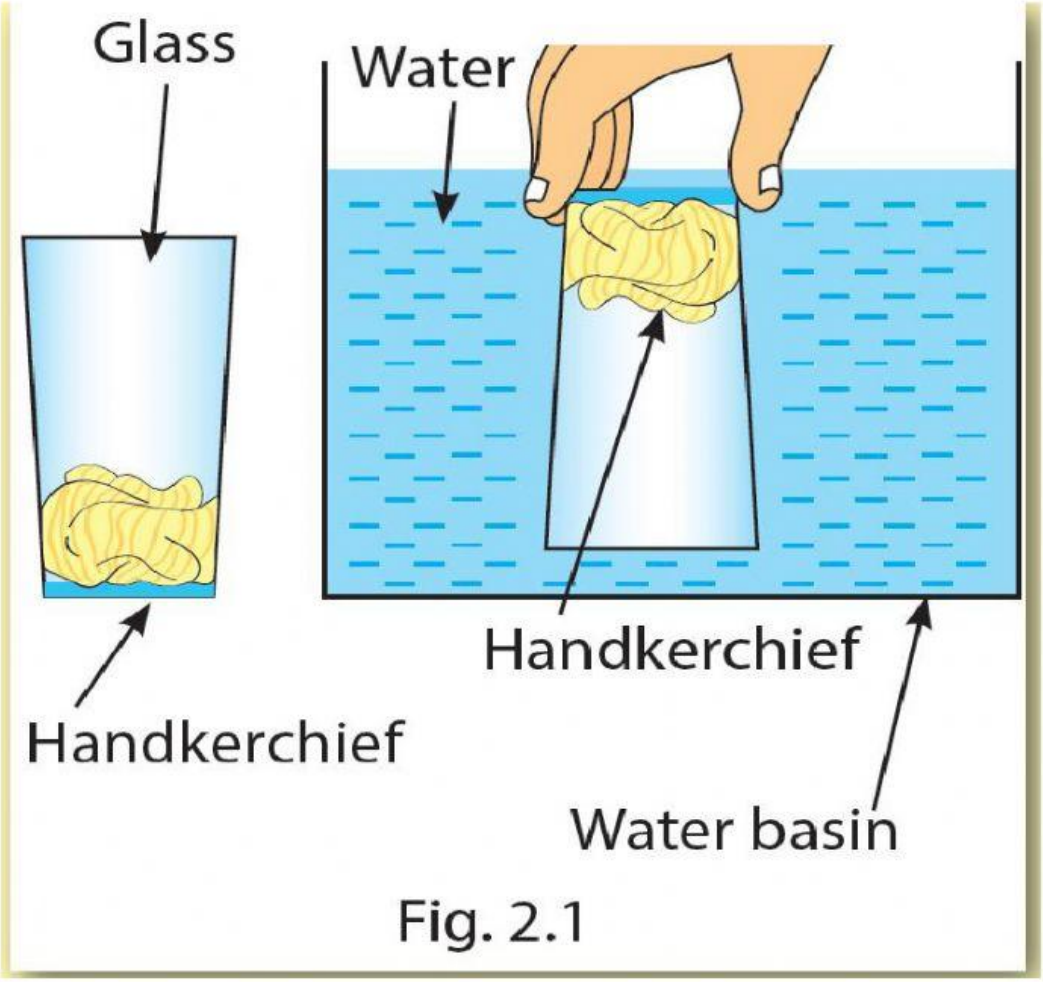

Fig. 2.1

Observe the following setup

What is concluded by this experiment? Select..

The conclusion is that **air occupies space.**

The conclusion is that air has a mass.

LIVEWORKSHEETS

You know that things without a mass and do not occupy space are known as energy.

What are the things around us can be dived into two main categories? Select…

as **matter** and **energy**.

As **Living things** and **Non-living things**

Match with Sinhala meaning

Matter	ඝන
Solid	වායුව
Gas	පදාර්ථය
Volume	තන්‍ය බව
Hardness	පරිමාව
Ductility	දැඩි බව

College, වියත් පරපුරක ජන්ම භූමිය මිනැස්රෝ, ( ) පීඨිකයෙකි.

LIVEWORKSHEETS

Read the passage. Give the answers

Water Pollution

There are some water bodies with different types of waste materials, bad smell and de-colourization. Addition of waste materials to water till it becomes unsuitable for consumption is known as water pollution. Even though there is only about 0.01% of water suitable for consumption, due to unawareness and carelessness of people, this limited amount of water is getting polluted.

How to define water pollution ?

What are the main reasons for water pollution ?

Send your answer sheet to Minasro College by touching on Finish
Good Start – Grow Smart with Minasro College, වියත් පරපුරක ජන්ම භූමිය මිනැස්රෝ, ඔබද එම වියත් පරපුරේ සාමාජිකයෙකි.
LIVEWORKSHEETS