Aktiviti 5

Tulis ayat matematik.

a

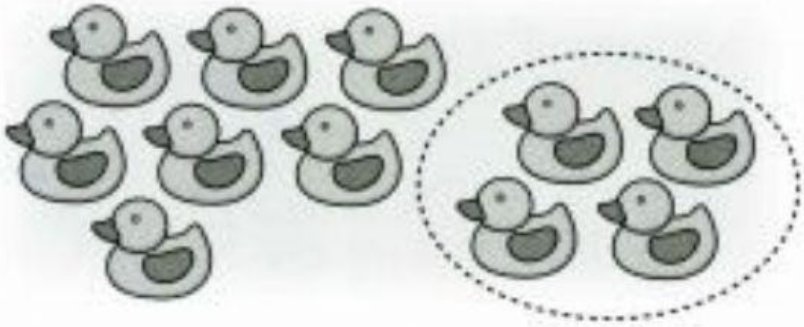

11 − 4 = ☐

b

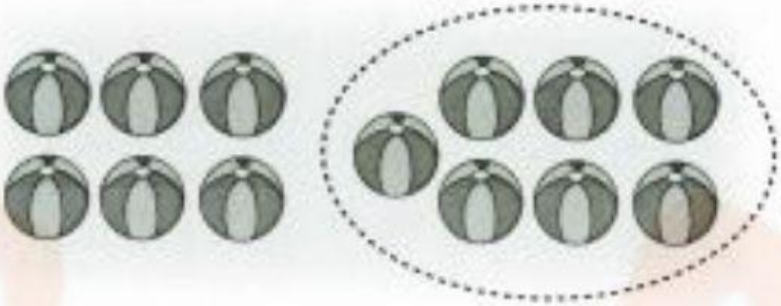

☐ − ☐ = ☐

c

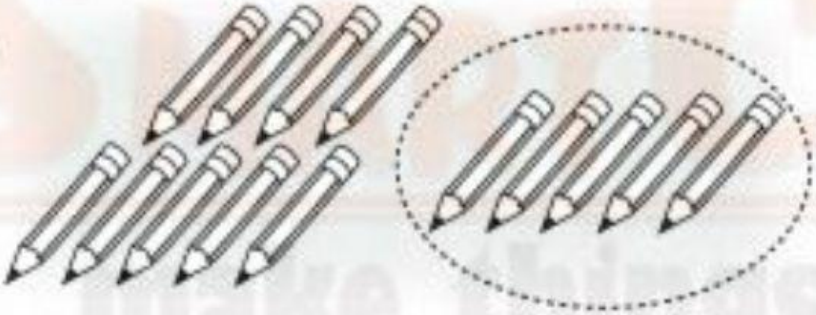

☐ − ☐ = ☐

d

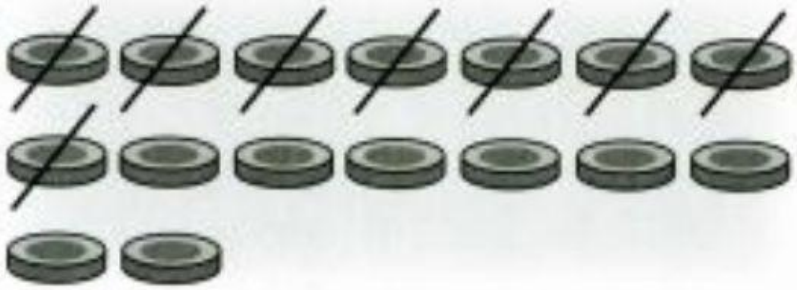

☐ − ☐ = ☐

e

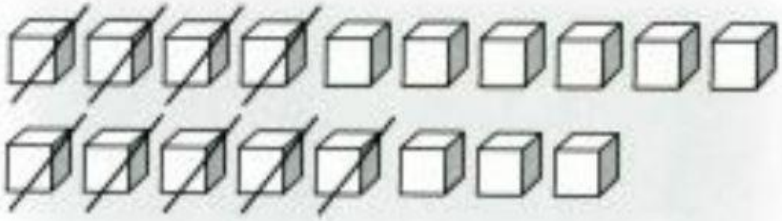

☐ − ☐ = ☐

LIVEWORKSHEETS