III. Worksheet

1. Count the beades in Each chain, write the correct number in the following box.

Eg:

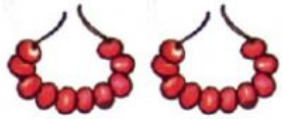	= 20
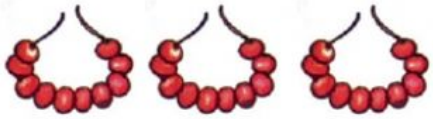	=
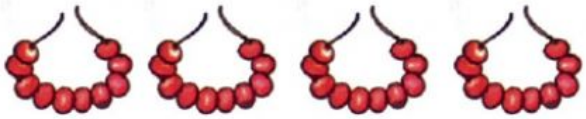	=
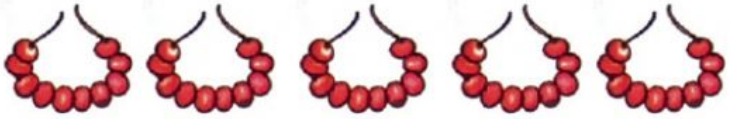	=
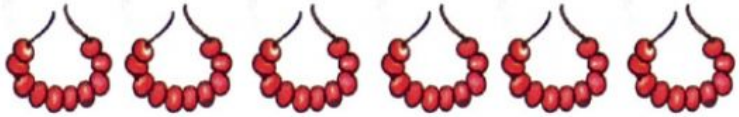	=
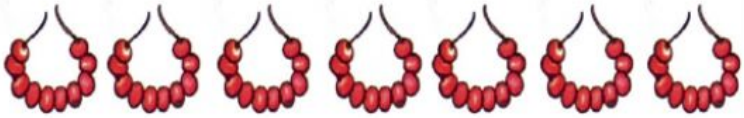	=
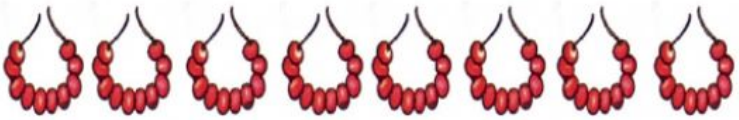	=

2. Count the bundles of sticks and the loose sticks in the following pictures and write the number in blank boxes.

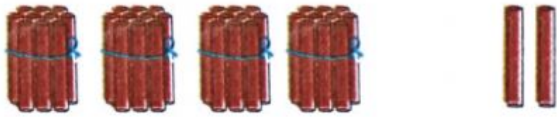

Tens	Ones
4	2

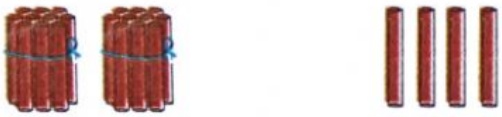

Tens	Ones

LIVEWORKSHEETS