Asynchronous Activity

Find the LCM using factor tree.

19

LCM:___

45

11

LCM:___

12

7

LCM:___

28

LIVEWORKSHEETS