SCIENCE YEAR 5 CERDAS (WITH TEACHER RATNA)

ELECTRICITY

1.

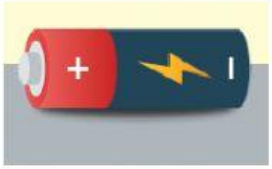

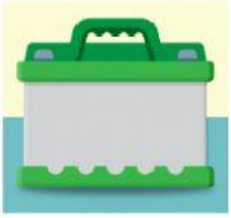

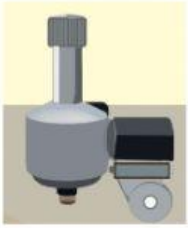

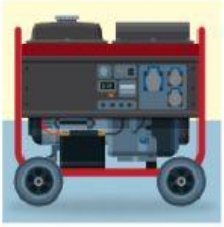

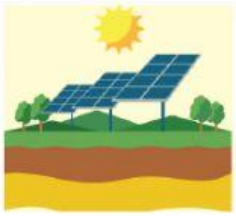

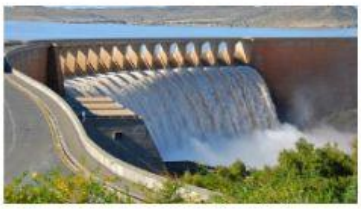

Name the sources that produces electrical energy.

dynamo	dry cell	accumulator
generator	hydroelectric	solar cell

LIVEWORKSHEETS

2. Electrical components and symbol. Fill in the box with the correct answer.

Electrical component	Symbol	Function
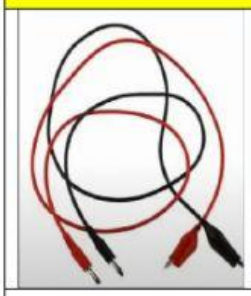		To allow the flow of electrical charges.
	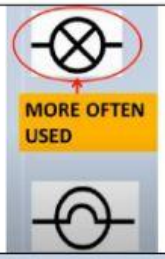	Will light up in the presence of electricity
	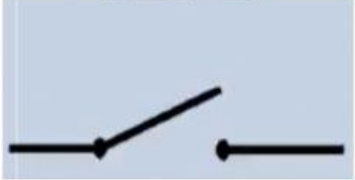	To connect and break electrical circuit.
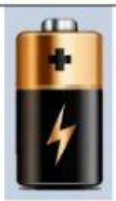		A source of electricity

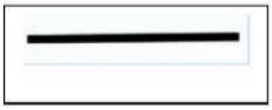

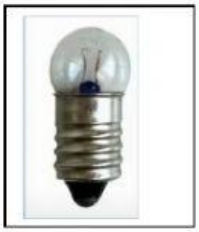

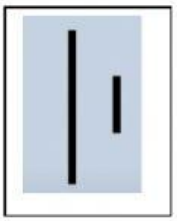

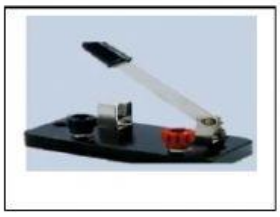

LIVEWORKSHEETS