Lengkapkan. Bilang menaik enam-enam.

a) 3 ☐ ☐ 21 27 ☐

b) ☐ 57 ☐ 69 ☐ 81

c) 12 18 ☐ 30 ☐ 42

Lengkapkan. Bilang menurun enam-enam

a) 33 ☐ 21 15 9 ☐

b) 81 ☐ 69 ☐ 57 ☐

c) ☐ ☐ 30 24 18 12

LIVEWORKSHEETS