姓名：_____

看图写出加法算式

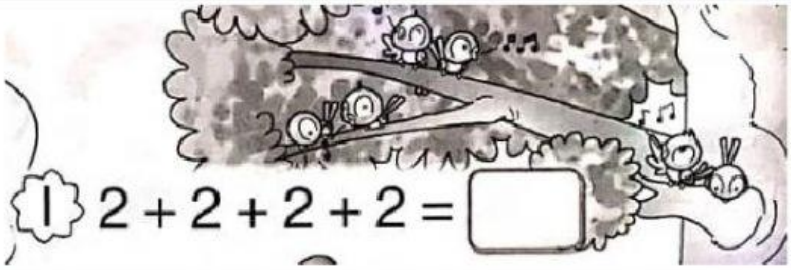

1 2 + 2 + 2 + 2 = ☐

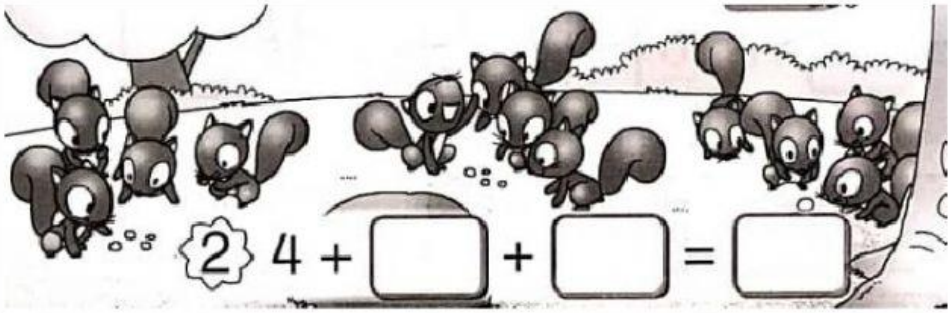

2 4 + ☐ + ☐ = ☐

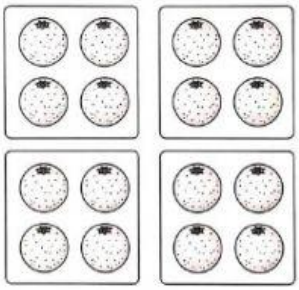

3 ☐ + ☐ + ☐ + ☐ = ☐

4.

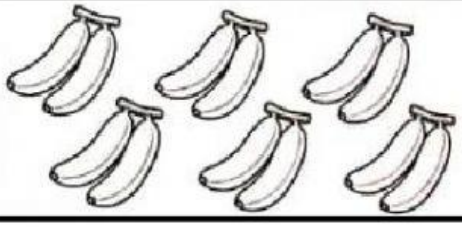

5.

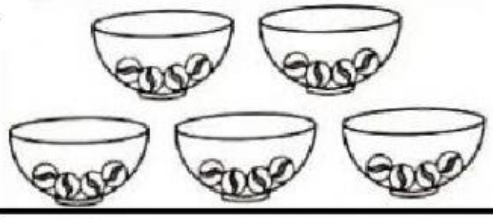

6.

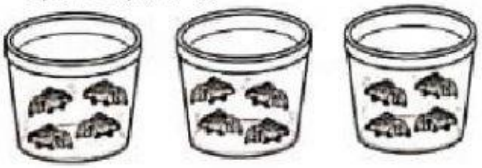

圈出正确的答案

4 + 4 + 4

4 + 4 + 4 + 4

7.

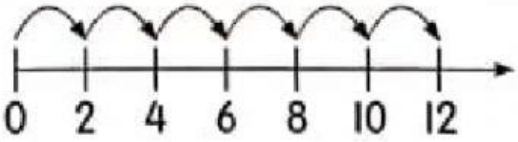

圈出正确的答案

2 + 2 + 2 + 2 + 2

2 + 2 + 2 + 2 + 2 + 2

LIVEWORKSHEETS