Name.....nickname.....No. .....class 3/.....

Write the name of each shape in the box

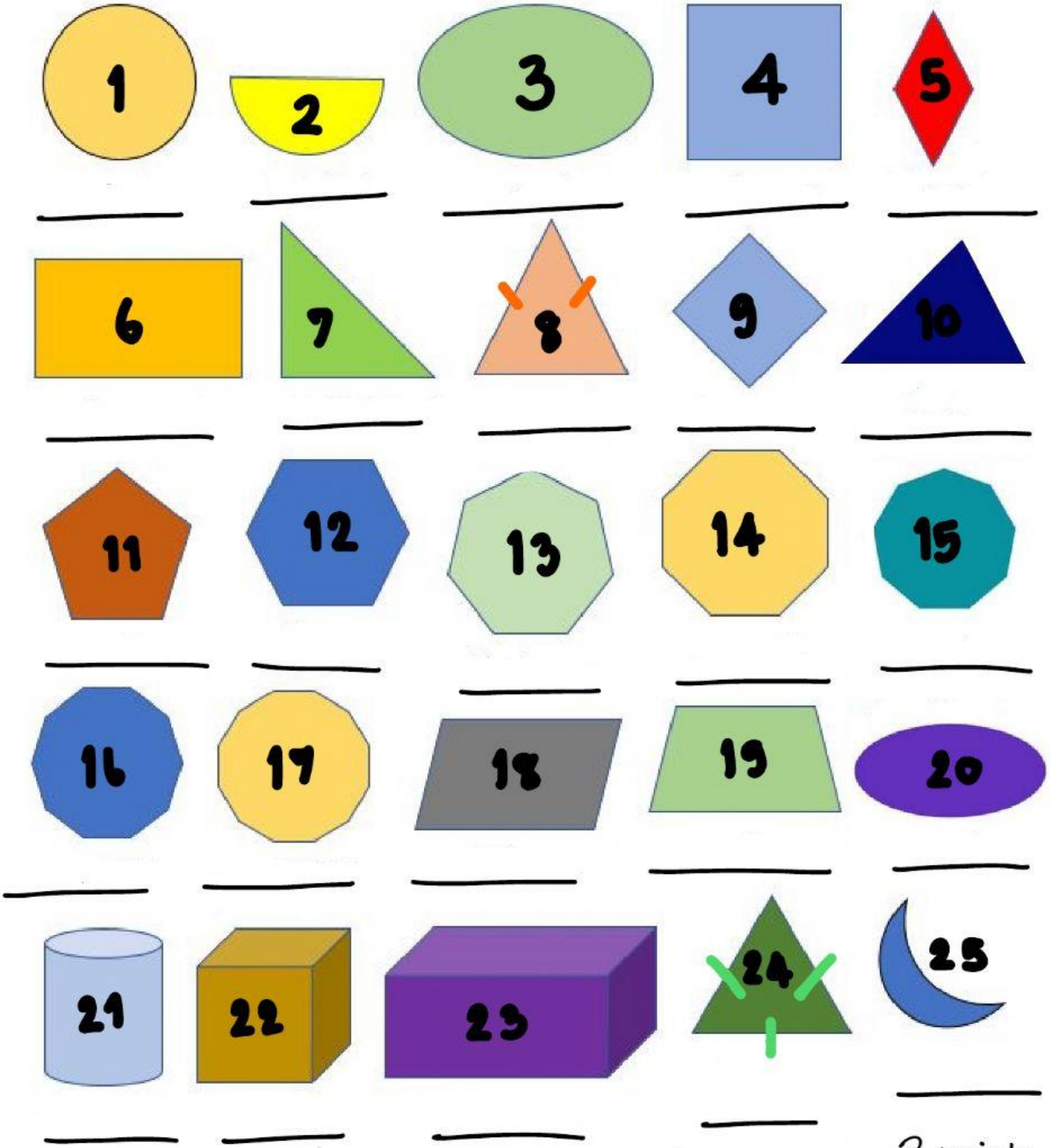

3 points

LIVEWORKSHEETS

Shape of 3 D

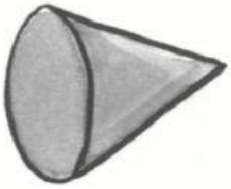

1.

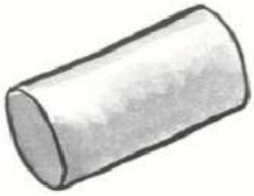

2.

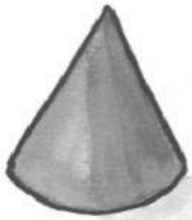

3.

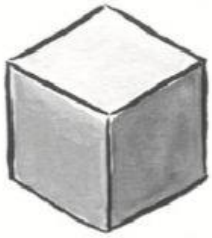

4.

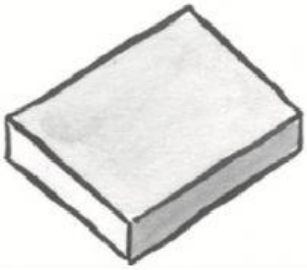

5.

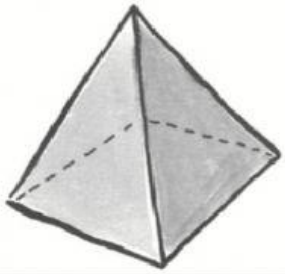

6.

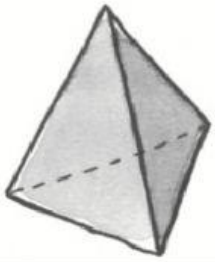

7.

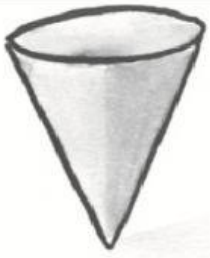

8.

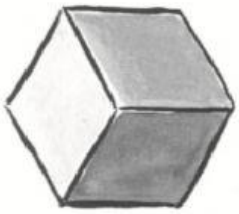

9.

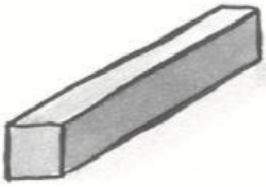

10.

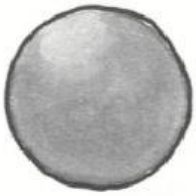

11.

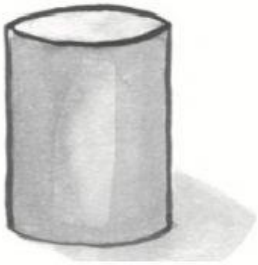

12.

LIVEWORKSHEETS