A. Match

Padankan

0.9

0.6

0.4

0.3

0.8

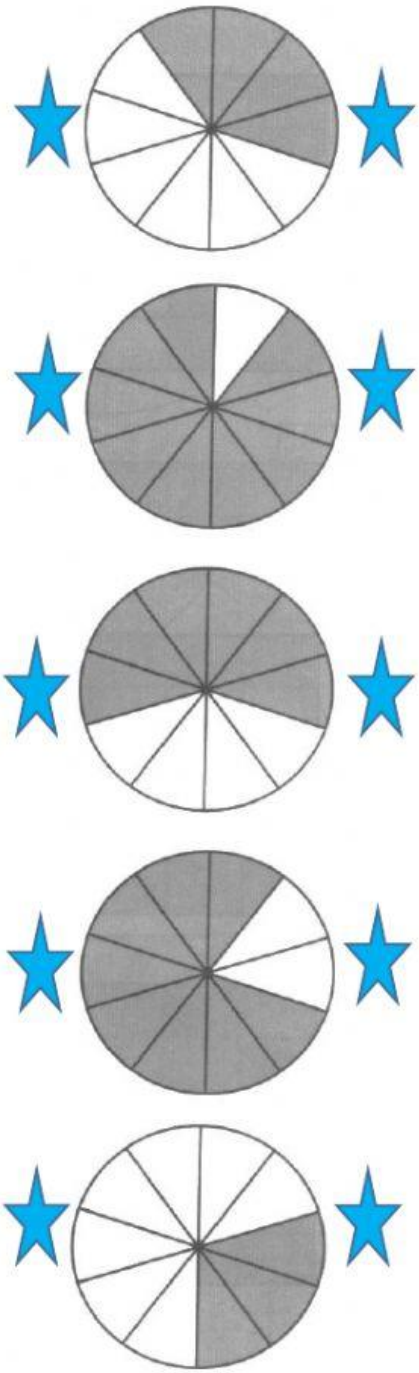

$\frac{4}{10}$

$\frac{6}{10}$

$\frac{3}{10}$

$\frac{9}{10}$

$\frac{8}{10}$

LIVEWORKSHEETS

B. Write the value of decimals of the shaded region in numerals and words.

Tulis nilai perpuluhan bagi bahagian berlorek

	Numerals *Angka*	Words Perkataan
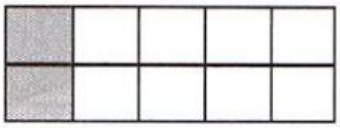	0.2	zero point two
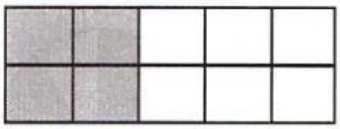		
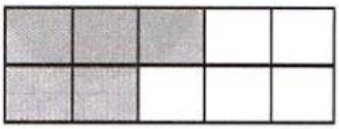		
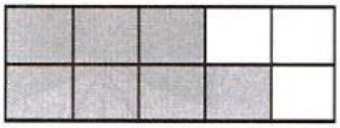		
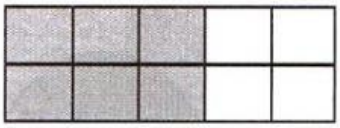		
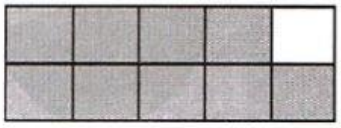		
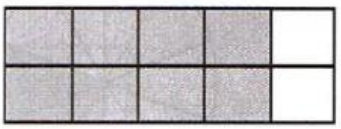		

LIVEWORKSHEETS