Look and label.

Forms of Energy			
Renewable		**Nonrenewable**	
1 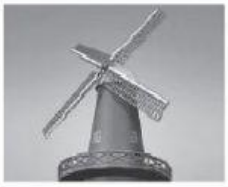	_____	4 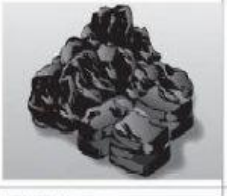	_____
2 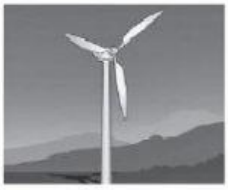	_____	5 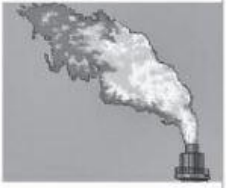	_____
3 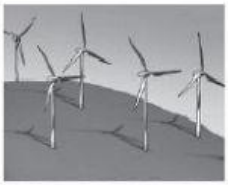	_____	6 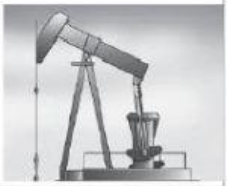	_____

Look and write.

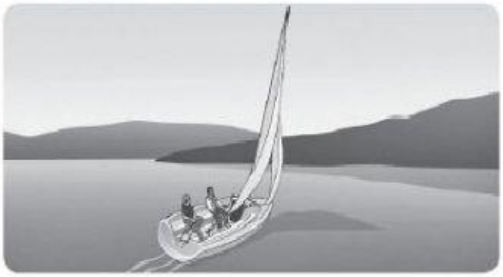

1 A _____ uses the wind to move across the water.

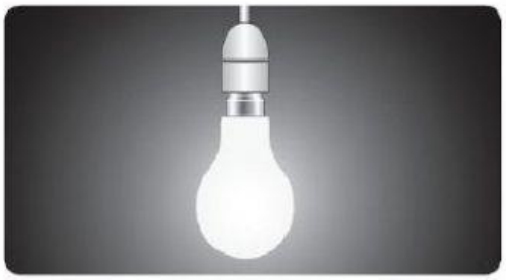

2 We use _____ to light our homes.

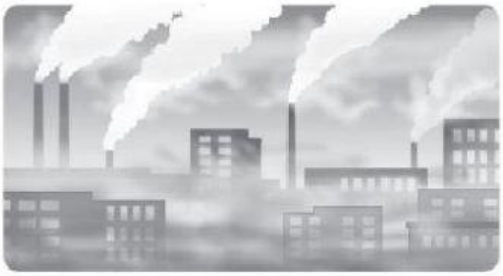

3 Burning coal makes air _____.

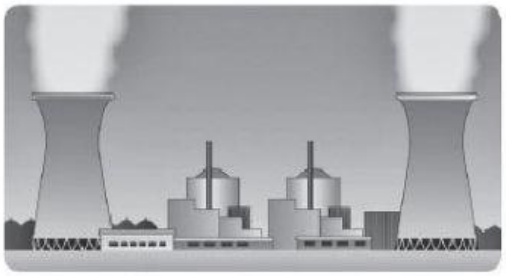

4 We make energy in a _____.

LIVEWORKSHEETS