Instituto Iberia
2do de primaria
Nombre:

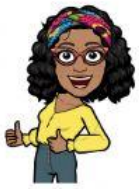

LAS CENTENAS

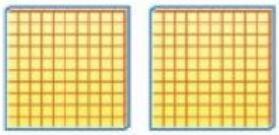

I- Une con una línea el modelo con la cantidad que corresponde.

400

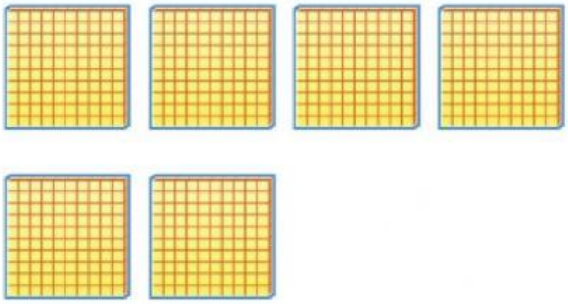

800

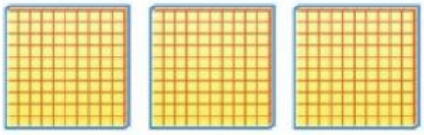

200

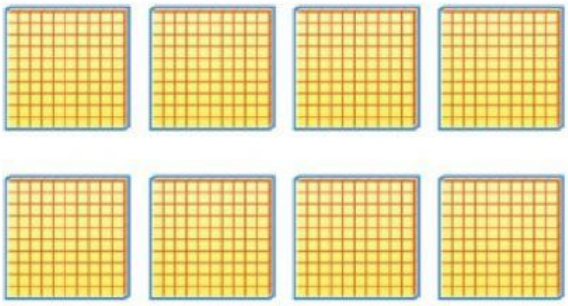

100

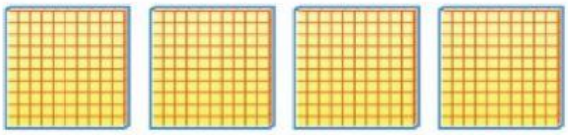

600

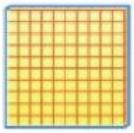

300

LIVEWORKSHEETS