Hari : Khamis

Tarikh : 24 Jun 2021

Nama : _____

Mata Pelajaran : Matematik

Kelas : PK 1

Kemahiran : Bilang nombor

Arahan : Lengkapkan urutan nombor berikut.

1.	710	720	730		
2.		630	640		660
3.			400	500	
4.	600				1000
5.	960		980		
6.	100		300		
7.	321	421			

LIVEWORKSHEETS