Circuit symbols mini-test

Name:

Complete the table by writing the correct component names in the boxes to the right of each circuit symbol.

Note that **spelling is important** in this test: if you do not spell the component names correctly then you will not be given the mark!

	Circuit symbol	Component name (spelling must be correct)
Q1	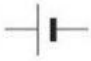	
Q2	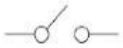	
Q3	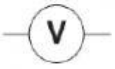	
Q4	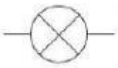	
Q5	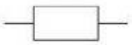	
Q6	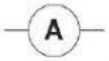	
Q7	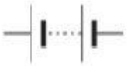	
Q8		

LIVEWORKSHEETS