What time is it?

1. Write the time on the clocks.

a) ___ : ___ It's one o'clock.

b) ___ : ___ It's five thirty.

c) ___ : ___ It's a quarter to eleven.

d) ___ : ___ It's twenty past nine.

e) ___ : ___ It's a quarter past two.

f) ___ : ___ It's twenty to six.

g) ___ : ___ It's eight thirty-four.

h) ___ : ___ It's five oh two.

i) ___ : ___ It's half past twelve.

1. What time is it? Write using PAST or TO when necessary.

a) 12:00 It's _____.

b) 11:30 _____.

c) 10:15 _____.

d) 09:45 _____.

e) 08:05 _____.

f) 07:55 _____.

g) 06:10 _____.

h) 05:50 _____.

LIVEWORKSHEETS

i) 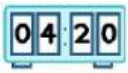

_____.

j) 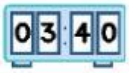

_____.

k) 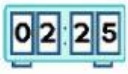

_____.

l) 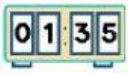

_____.

LIVEWORKSHEETS