Write the sources of electrical energy for the following objects.

1.	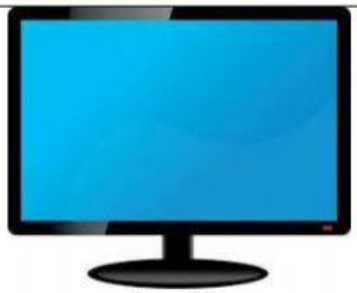 Television	2.	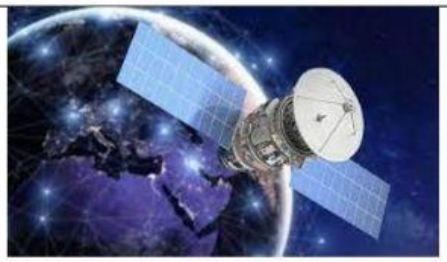 satellites
3.	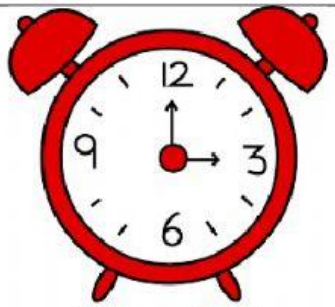 Alarm clock	4.	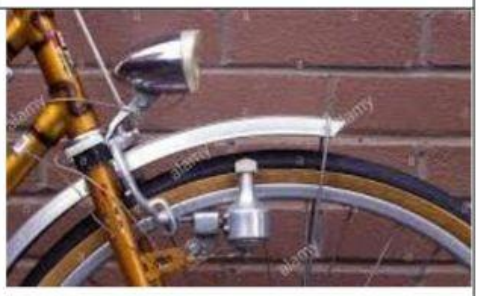 Bicycle lamp
5.	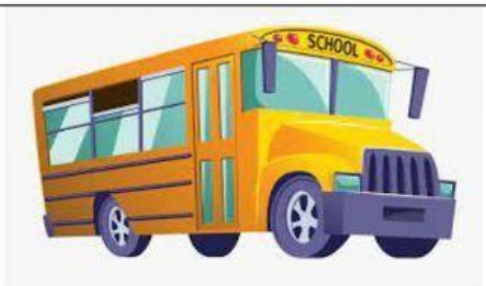 Bus	6.	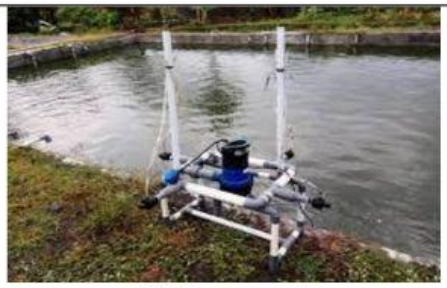 Fish pond
7.	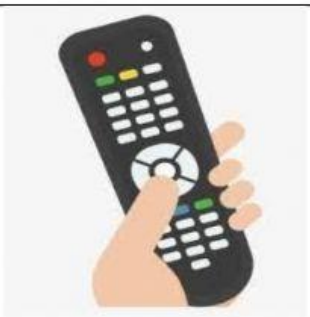 Remote	8.	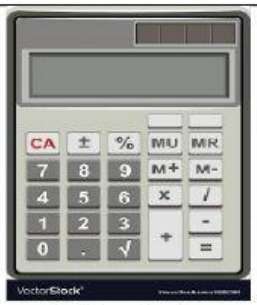 Calculator

LIVEWORKSHEETS