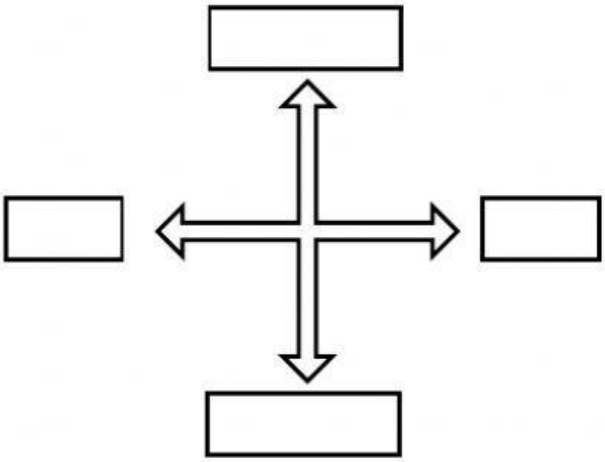

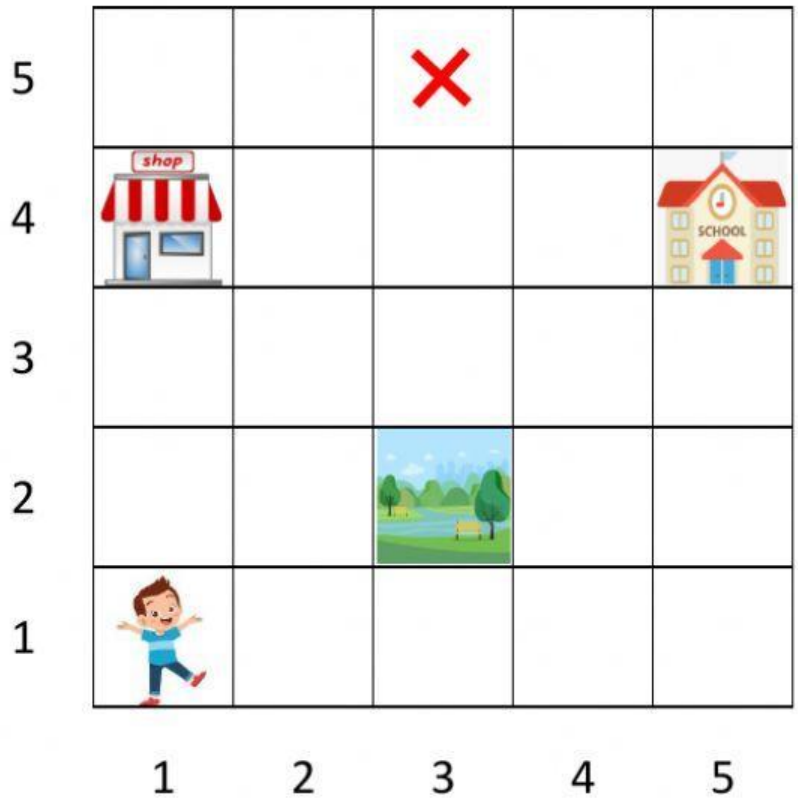

Drag and drop the directions in their correct place .

North South East West

The boy is moving two squares to the east and then one to the north . He will be in square

If the boy is in square 3,5 and he is moving one square to the south then two squares to the west . Where is he ?

Shop School

The boy wants to go from the shop to the school which direction will he move ?

North South East West

LIVEWORKSHEETS