Count The Shapes

Count the shapes on the right. Draw a line to the matching number on the left.

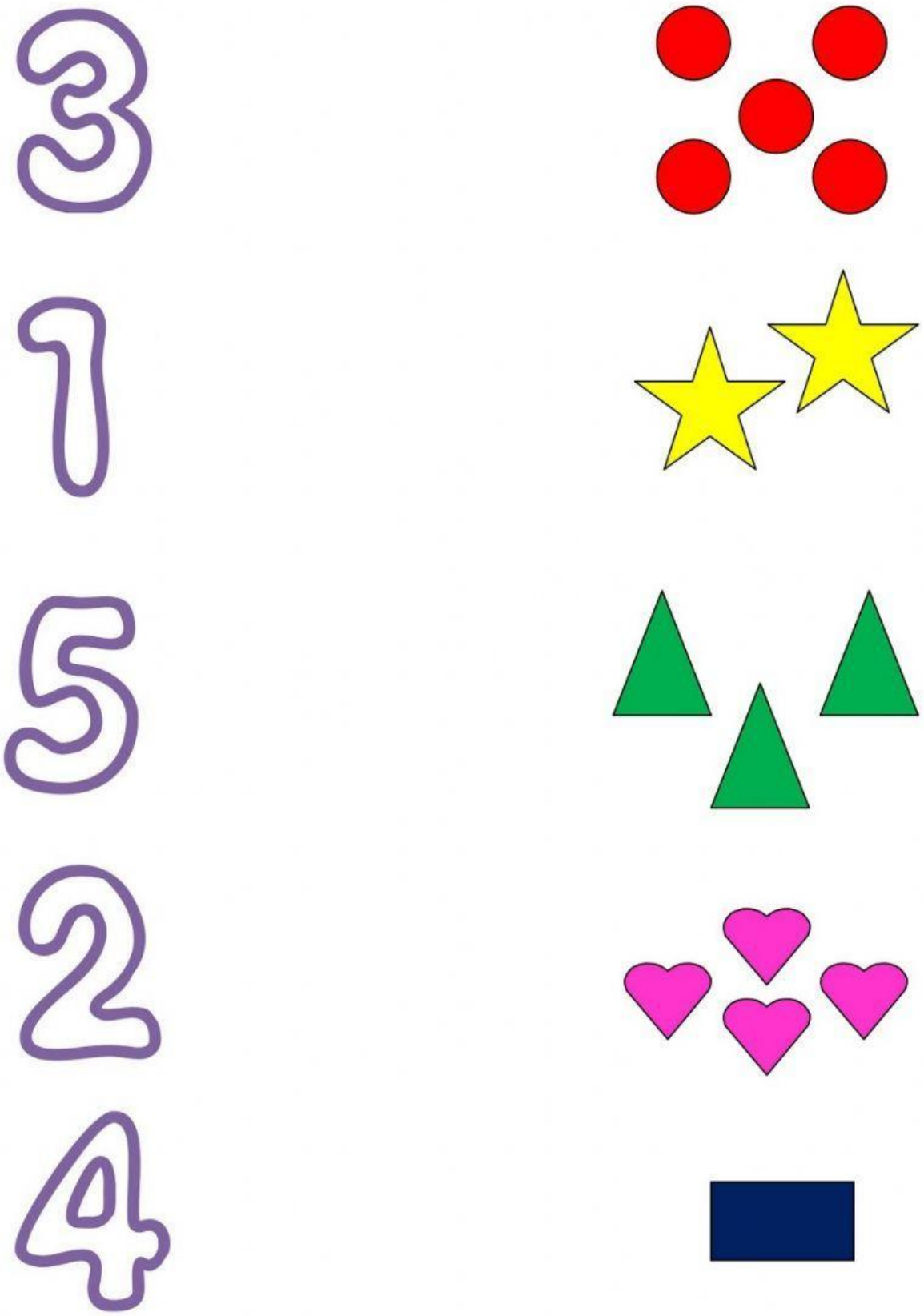