Anchor Chart - Unit 7

WATER CYCLE

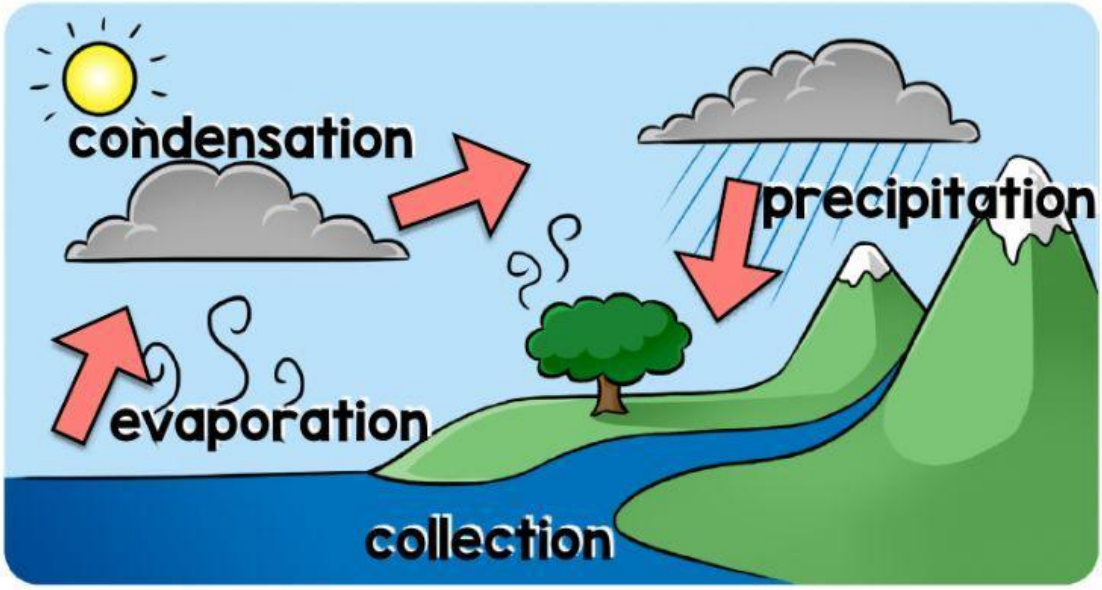

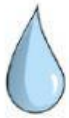

precipitation: water from sky/clouds

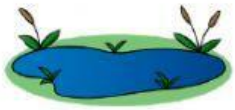

collection: water collects on the ground

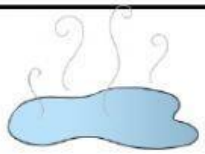

evaporation: water going up by changing into water vapor

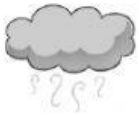

condensation: water vapor changes into liquid

Level 3

LIVEWORKSHEETS

Unit 7 Page 1 Name: _____ Date: _____

Match:

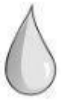
evaporation

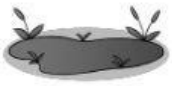
precipitation

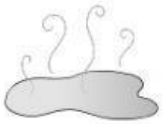
collection

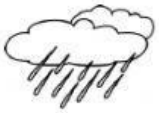
condensation

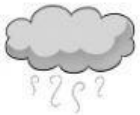
sun

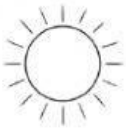
precipitation

Answer the questions:

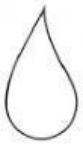
What does precipitation mean?

_____

_____

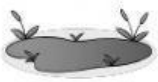
What does collection mean?

_____

_____

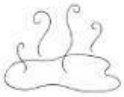
Where does water go when it evaporates?

_____

_____

LIVEWORKSHEETS

Unit 7 Page 2 Name: _____ Date: _____

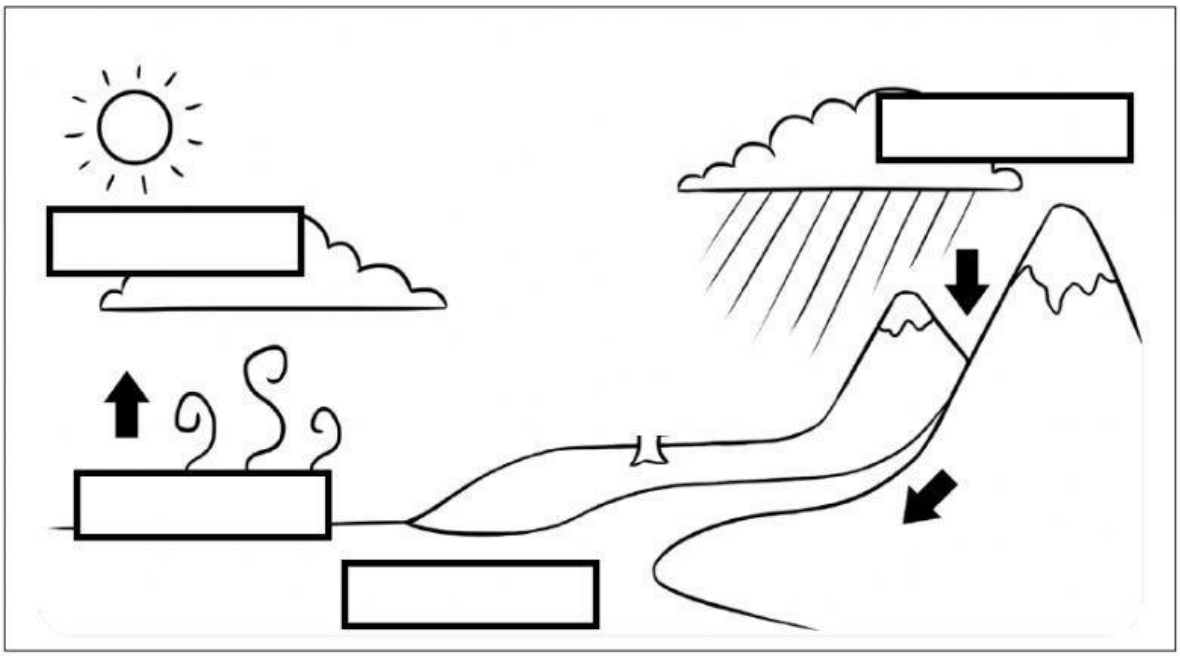

Fill in the names for each part of the water cycle:

List the definition of each term:

- precipitation: _____

  _____

- evaporation: _____

  _____

- condensation: _____

  _____

LIVEWORKSHEETS