Name:

Penny and Quarter Count

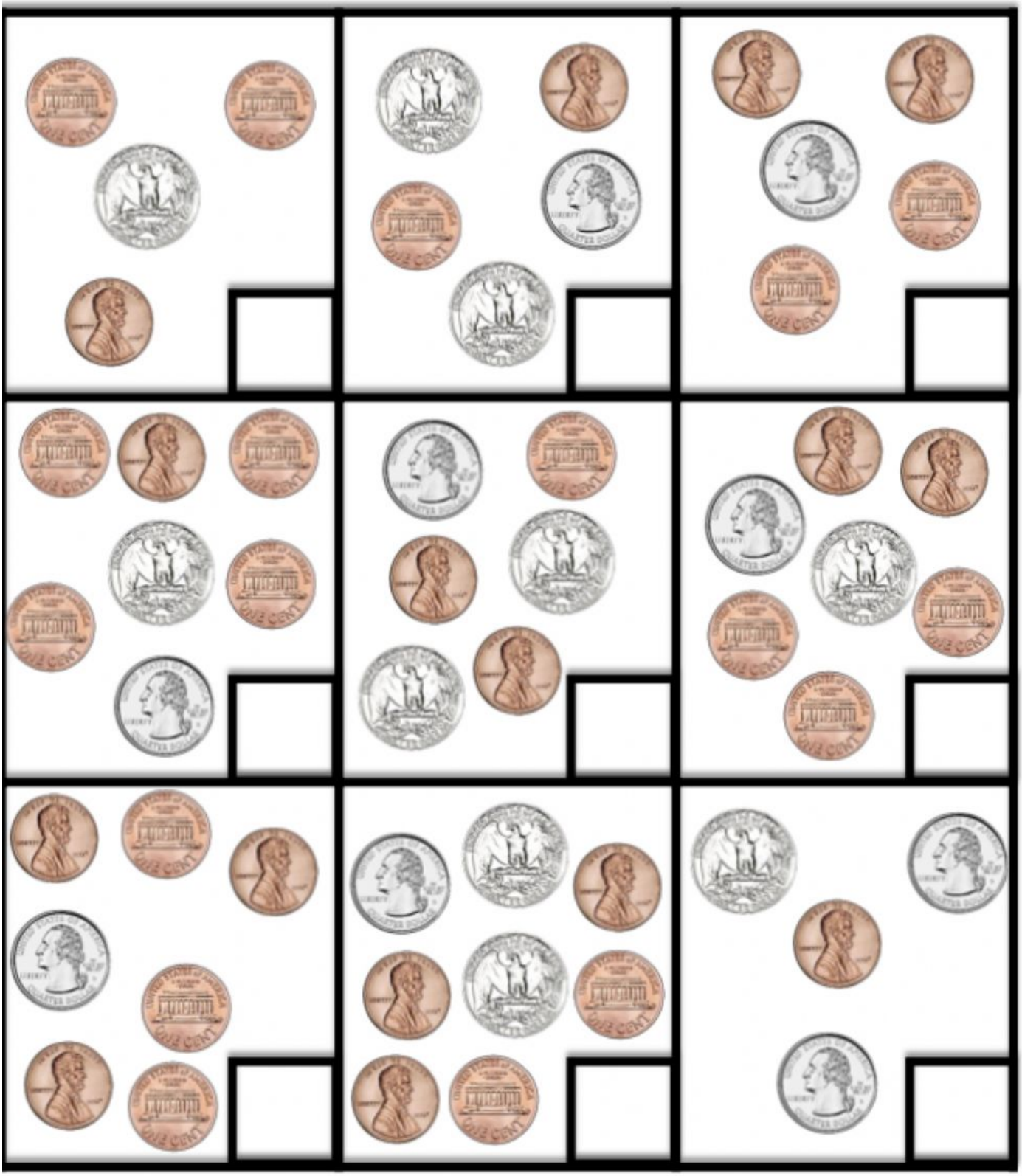

Find the value of the coins.