Name:

Penny and Dime Count

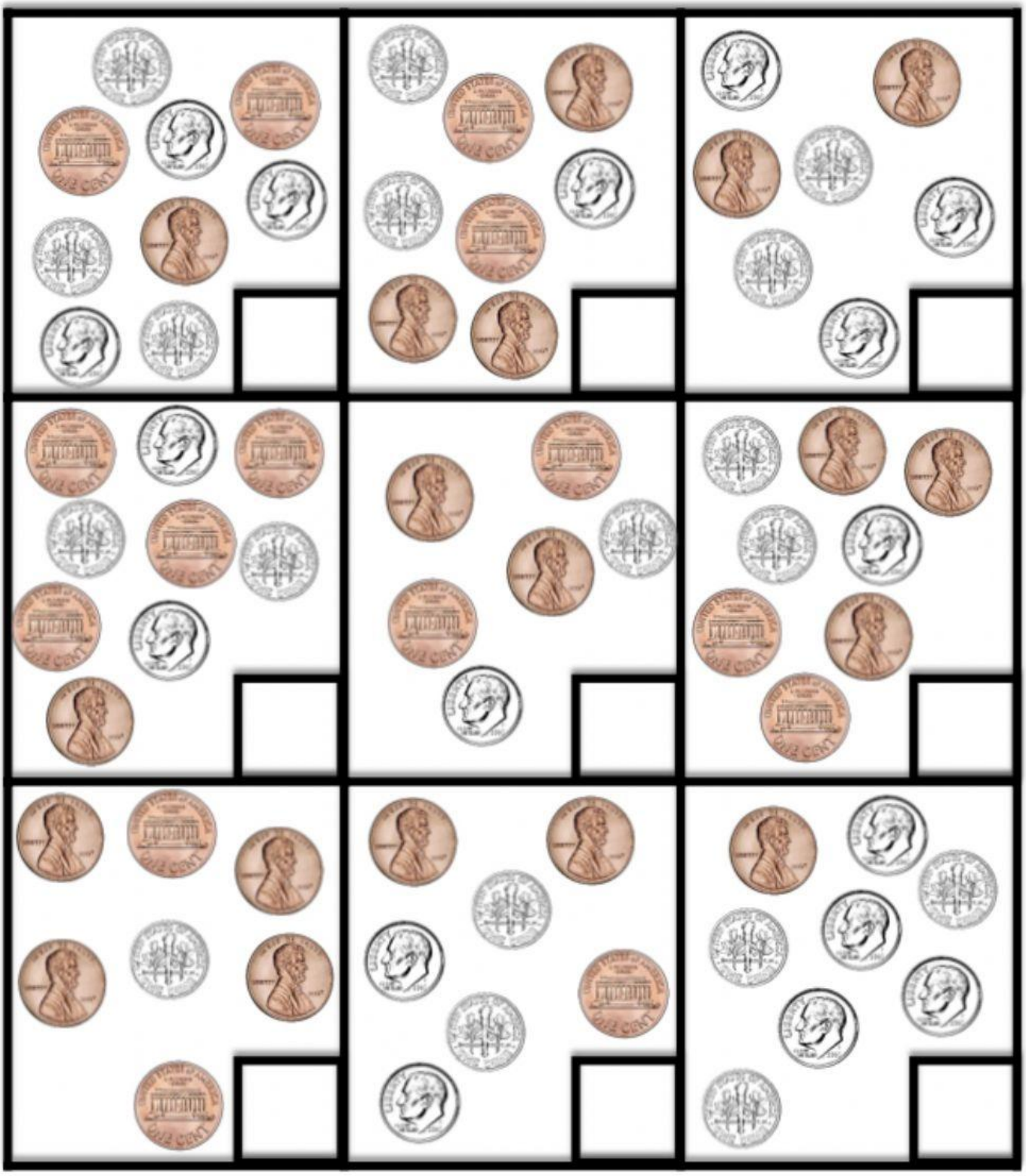

Find the value of the coins.