NOME:_____DATA:_____

1) MARQUE UM X NOS OBJETOS QUE SÃO PARECIDAS COM AS FIGURAS GEOMÉTRICAS PLANA QUE APARECE NO PRIMEIRO QUADRO:

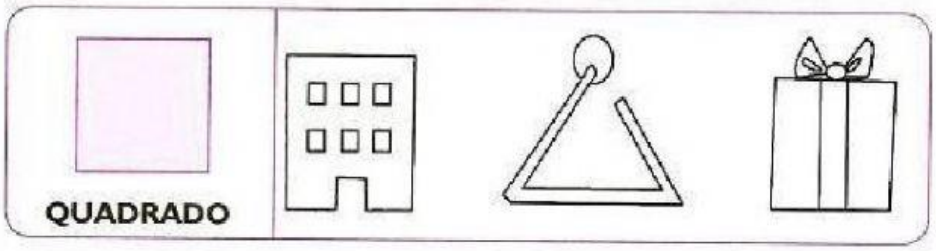

( ) ( ) ( )

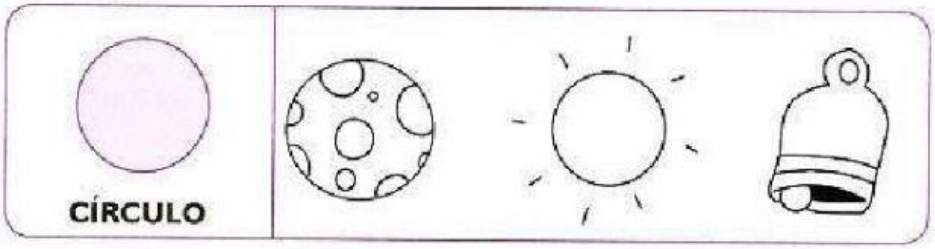

( ) ( ) ( )

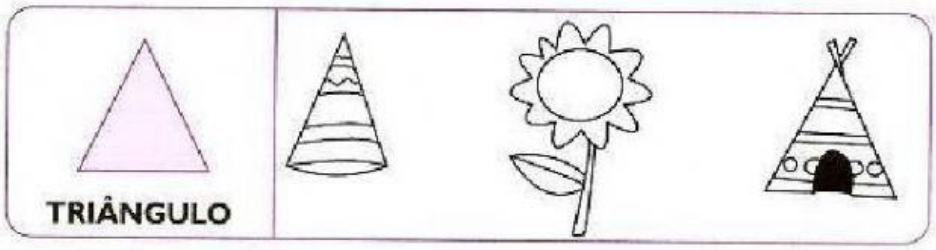

( ) ( ) ( )

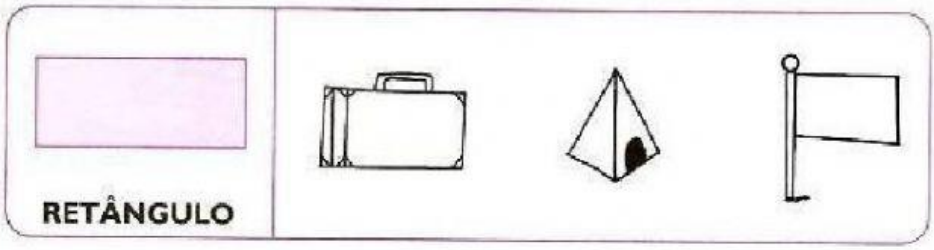

( ) ( ) ( )

2)

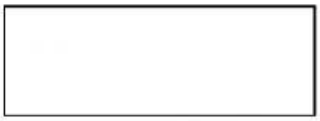

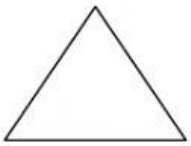

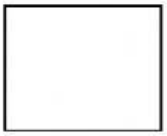

ESCERVA O NOME DAS FIGURAS:

_____ _____ _____

LIVEWORKSHEETS