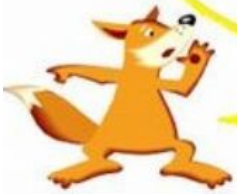

Count, sum and write the correct answer in the box.

DATE _____

NAME _____

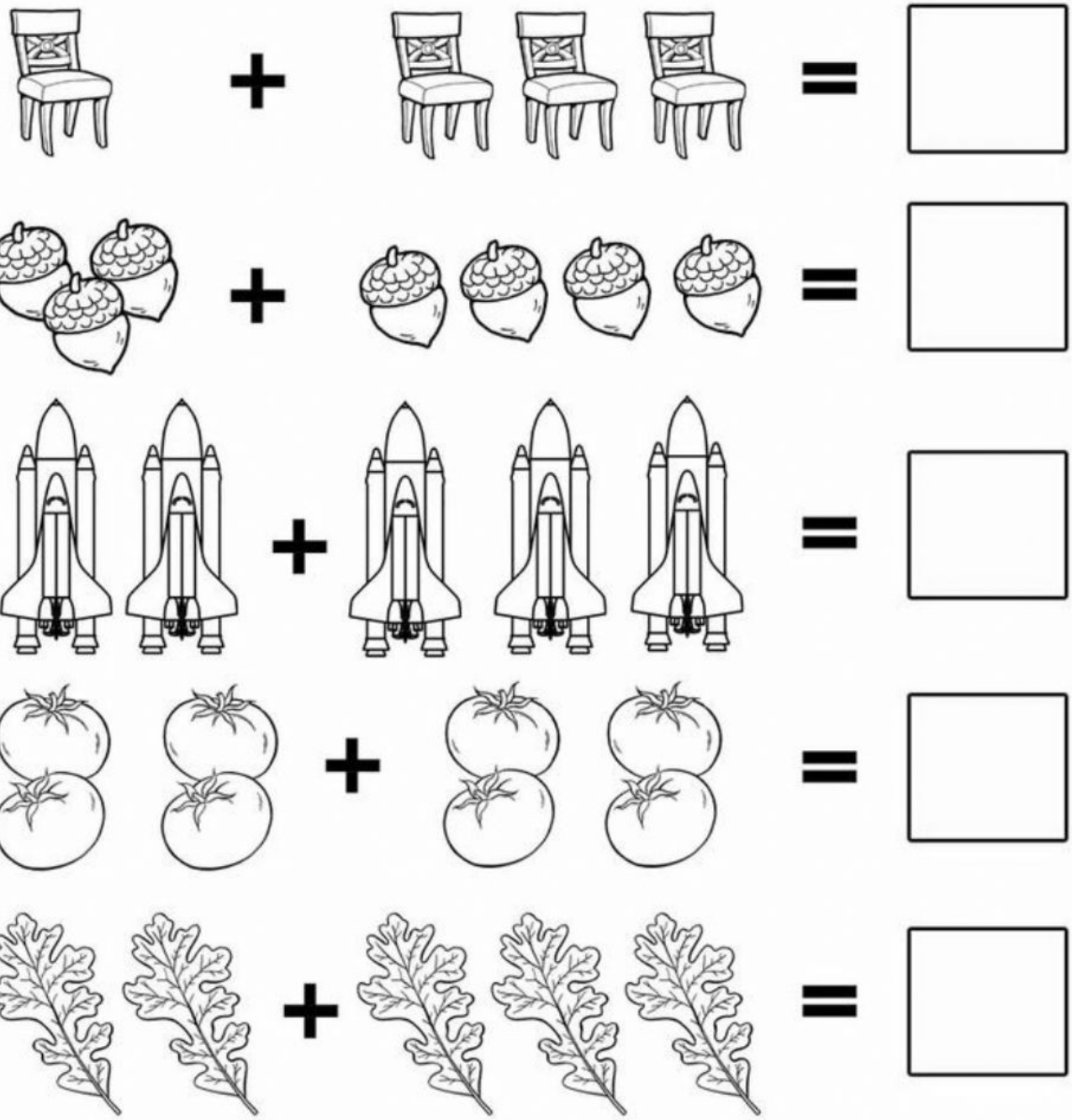

www.KidsUnder7.com LIVEWORKSHEETS