1- COLOCA Y SUMA

34 + 25

27 + 11

15 + 23

43 + 12

2-COLOCA Y RESTA

35 – 12

53 – 43

47 – 45

59 – 47

3-COMPLETA

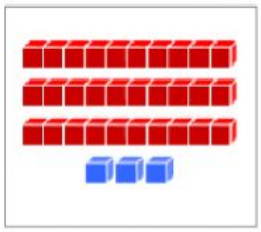

+

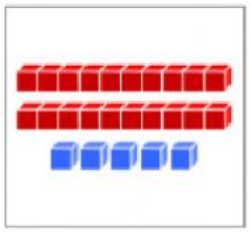

=

___ D y ___ U

___ D y ___ U

___ D y ___ U

LIVEWORKSHEETS