ÍNDIO

LUCIANA GISELLE

NOME:

ESCREVA OS NOMES DA FIGURAS E REGISTRE A LETRA INICIAL E A QUANTIDADE DE LETRINHAS

	NOME	LETRA INICIAL	QUANTIDADE
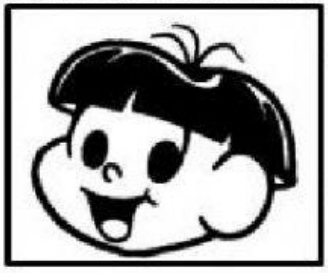			
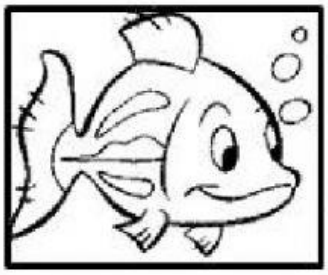			
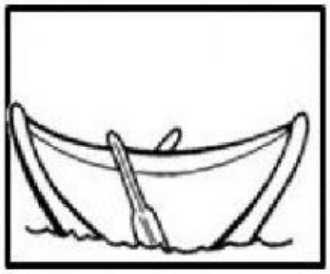			
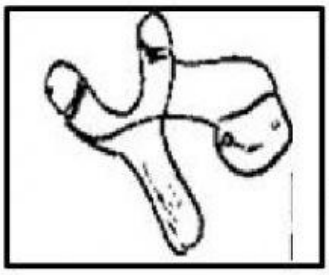			
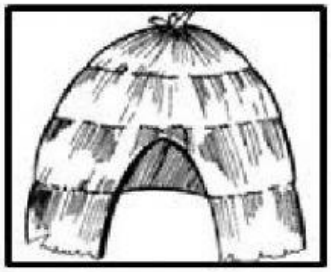			

LIVEWORKSHEETS

MATEMÁTICA DO ÍNDIO

- Quantos cocares!
- Quantas penas tem cada um? Escrever no ○ ao lado.

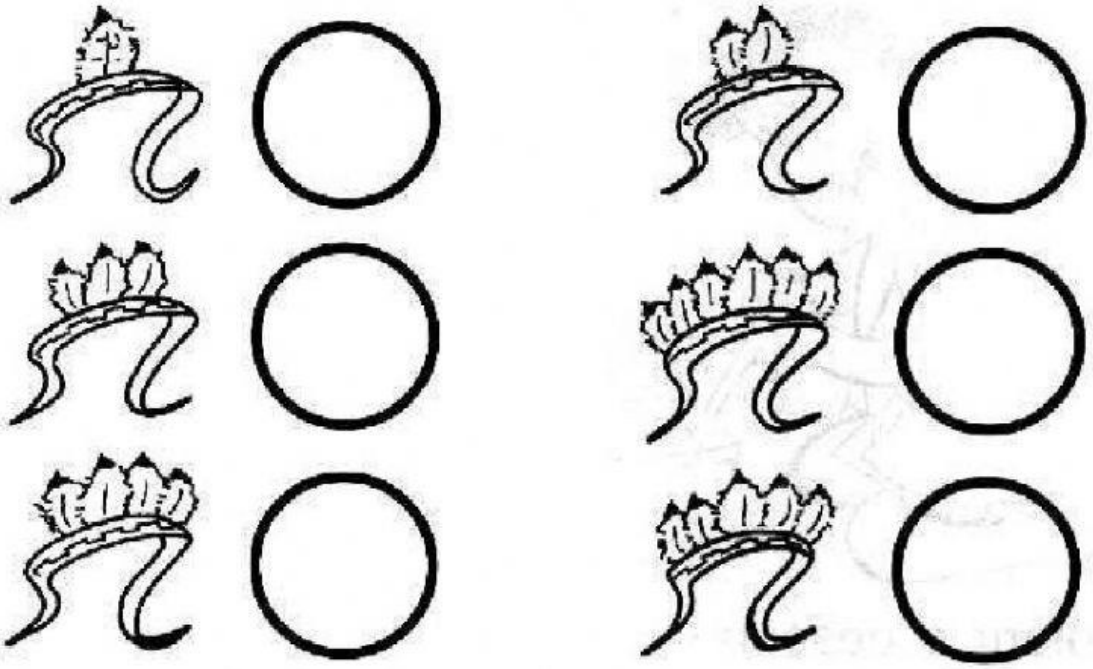

- Escrever ao lado de cada quadro o número que corresponde à quantidade de figuras.

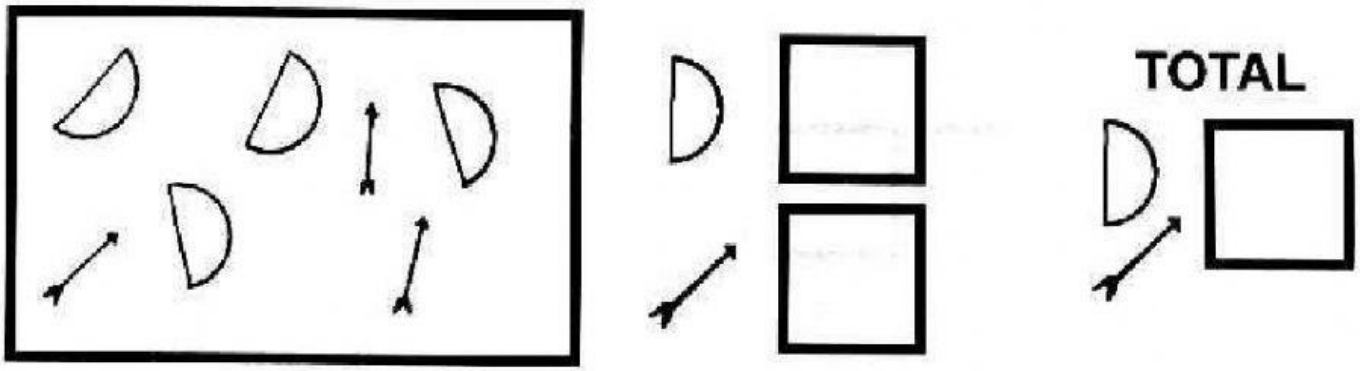

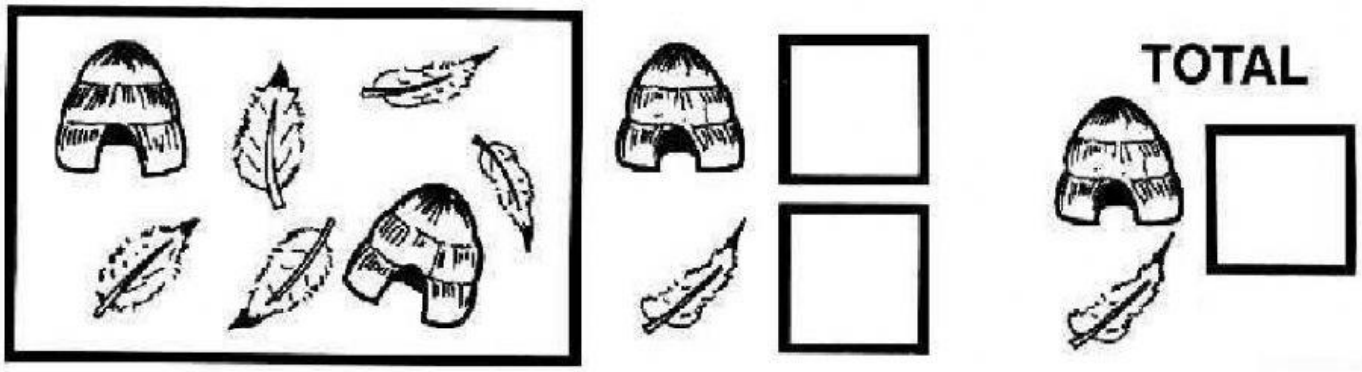

LIVEWORKSHEETS