UNITED ARAB EMIRATES
MINISTRY OF EDUCATION
Al Dahfra
Al Selaa School (KG & cycle 1)

الإمارات العربية المتحدة
وزارة التربية والتعليم
الظفرة
روضة ومدرسة السلع

I can read the information on a bar graph.

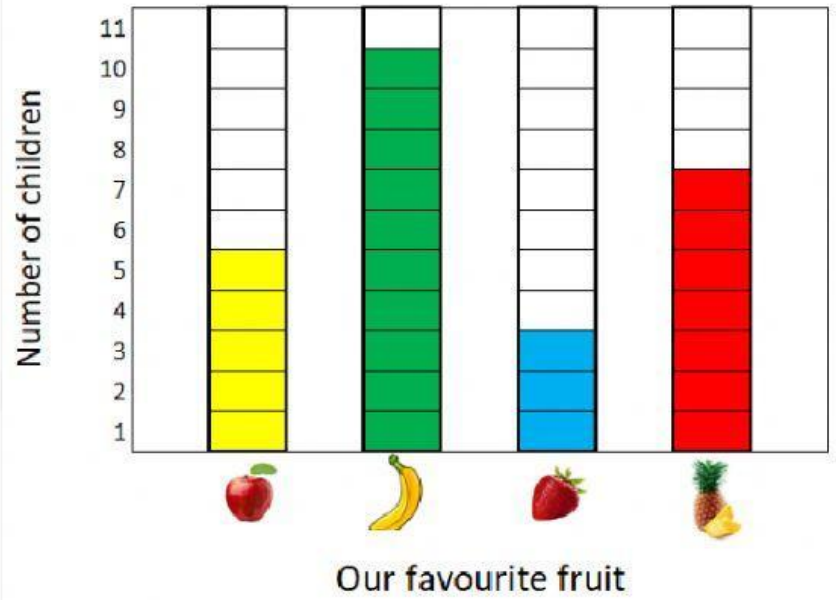

1. How many children like apples? 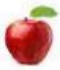 _____

2. How many children like bananas? 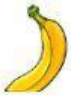 _____

3. How many children like strawberries? 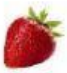 _____

4. How many children like pineapples? 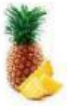 _____

5. Which fruit is the most liked? _____

6. Which fruit is the least liked? _____

By: Kesagee Govender

LIVEWORKSHEETS