Volumen _ parte 2

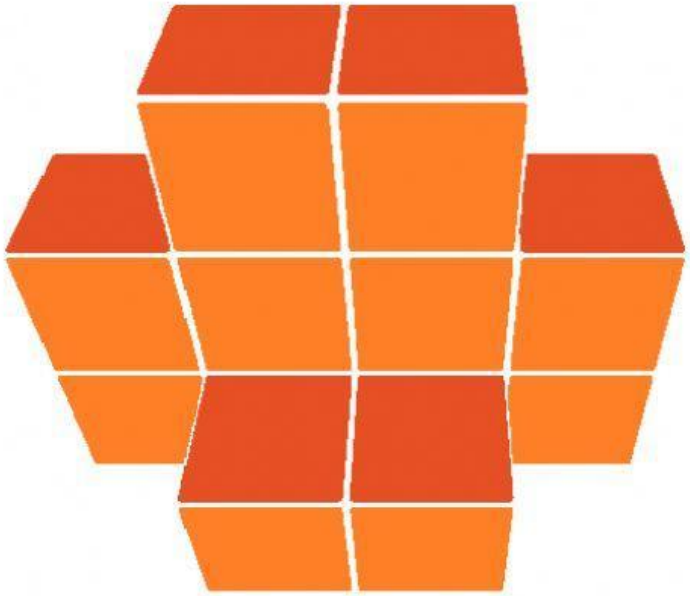

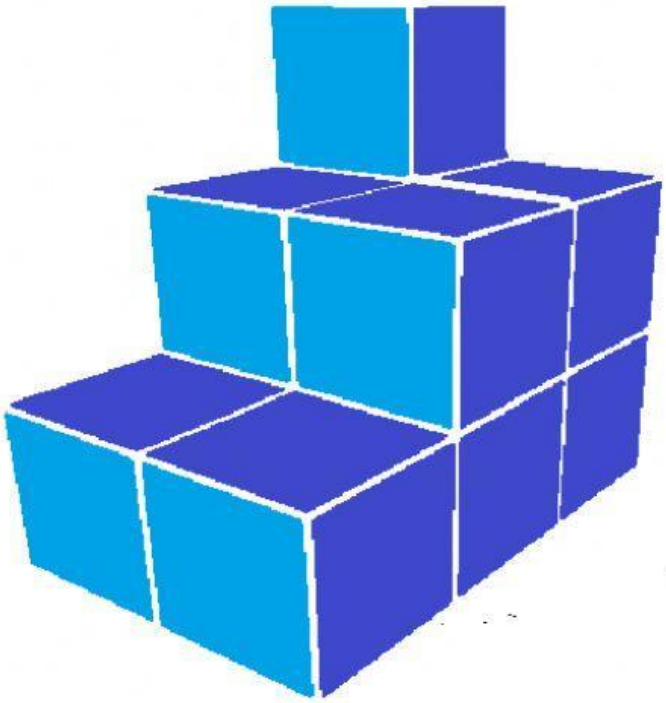

Escribe en cada recuadro las cantidad de unidades cúbicas (u^3) que tiene cada cuerpo.

Volumen: _____ u^3

Volumen: _____ u^3

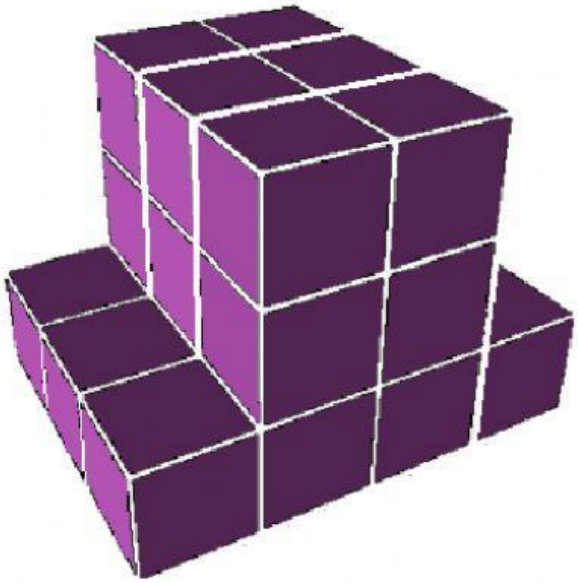

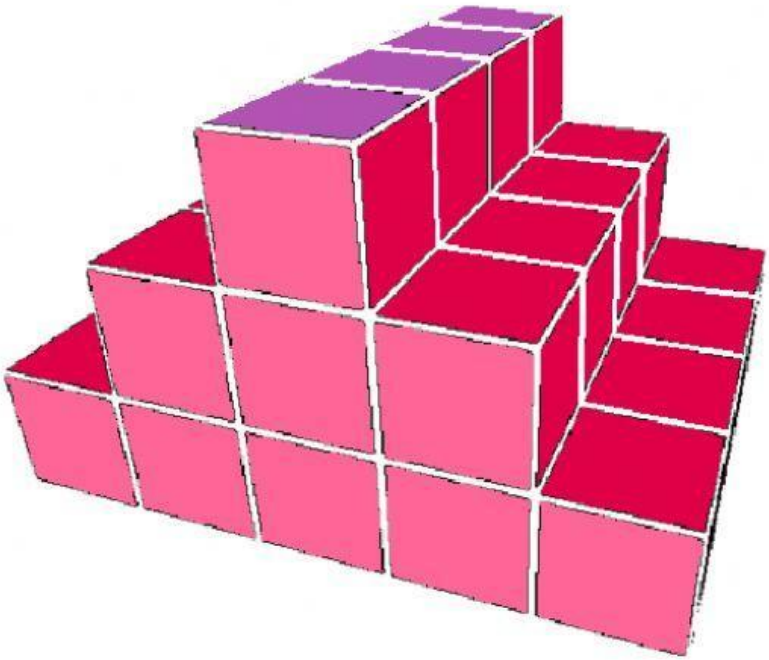

Volumen: _____ u^3

Volumen: _____ u^3

LIVEWORKSHEETS

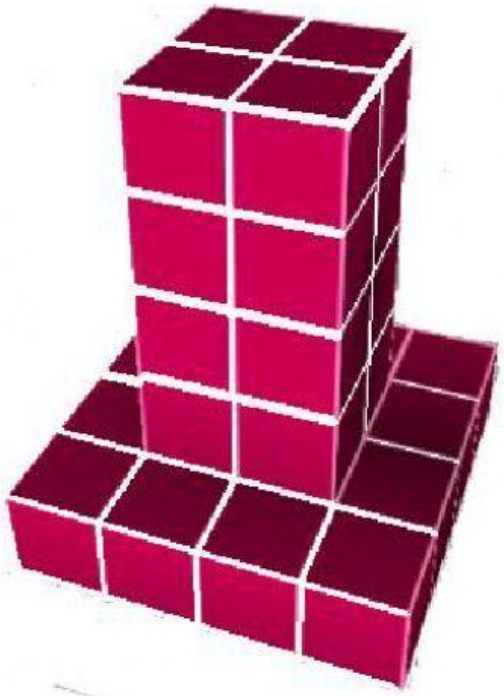

Volumen: _____ u^3

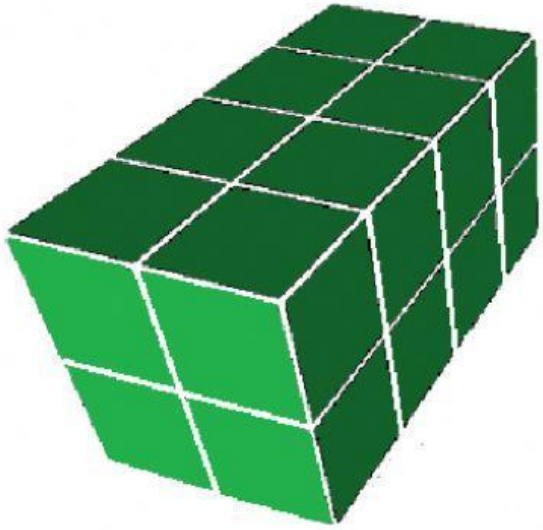

Volumen: _____ u^3

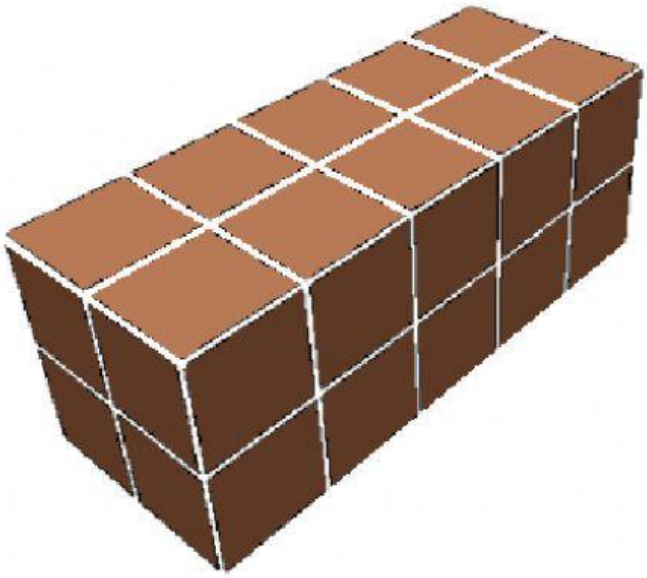

Volumen: _____ u^3

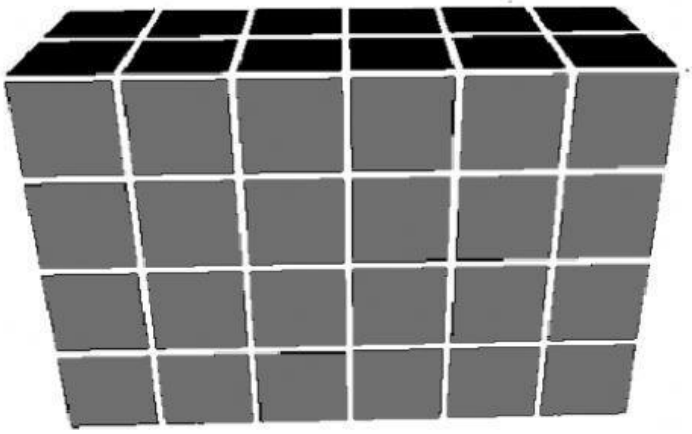

Volumen: _____ u^3

LIVEWORKSHEETS

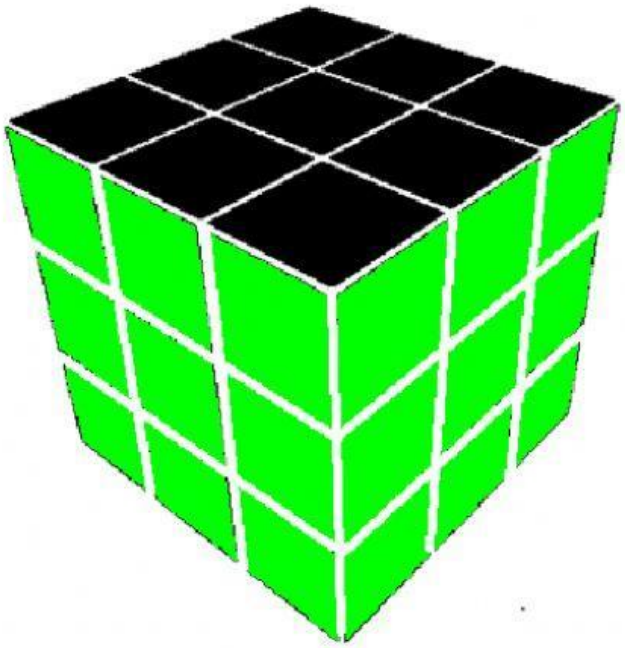

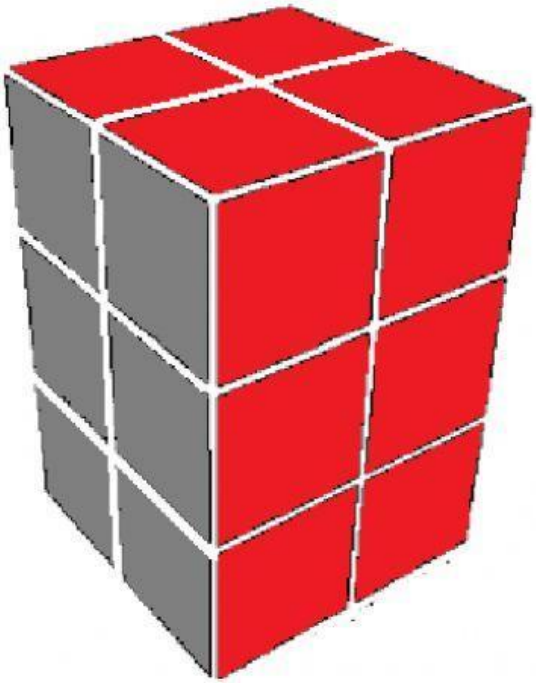

Volumen: _____ u^3

Volumen: _____ u^3

LIVEWORKSHEETS