Name Date

COUNTING TOONIES SHEET 2

Count the toonies. Work out the amounts in dollars.

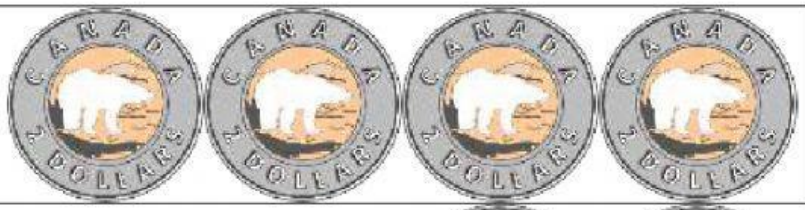	= $___
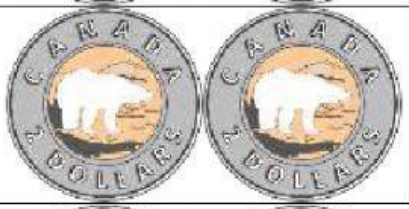	= $___
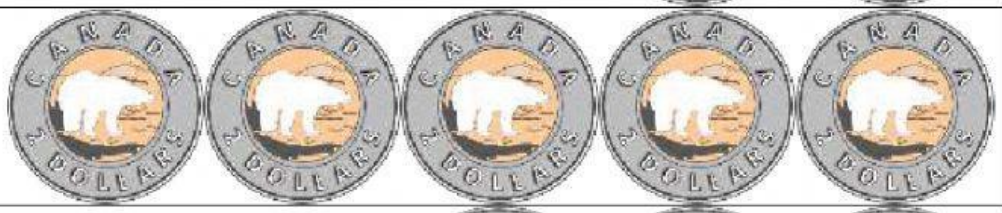	= $___
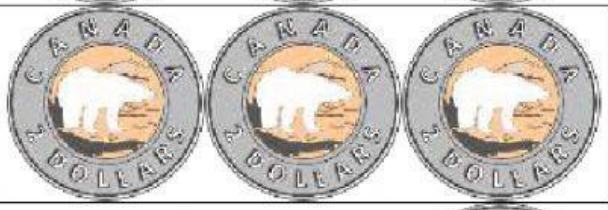	= $___
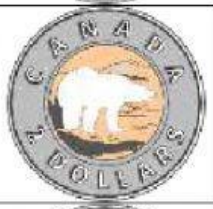	= $___
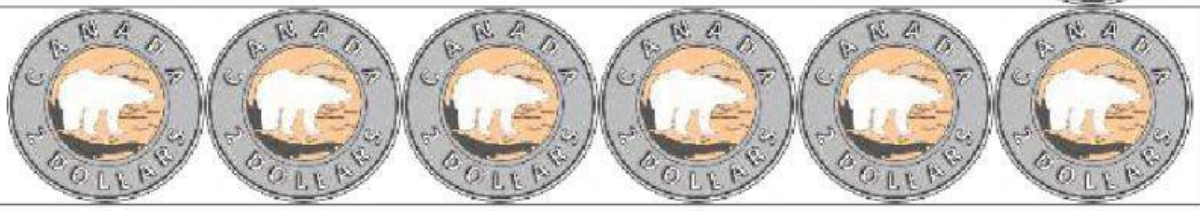	= $___

Fill in the correct amounts

____ toonies makes $8

____ toonies makes $4

____ toonies makes $10

____ toonies makes $12

LIVEWORKSHEETS