What is the time?

Fill in each blank with the correct time.

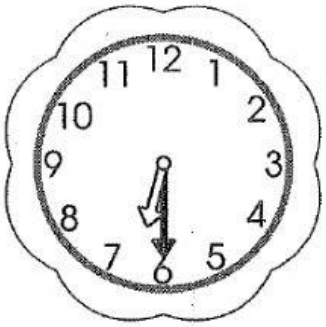

Half past _____

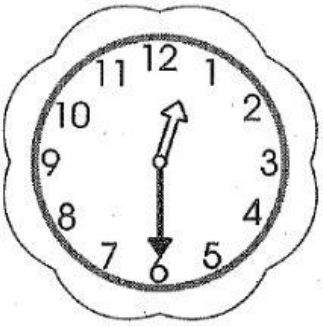

Half past _____

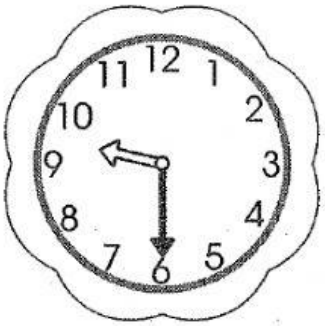

Half past _____

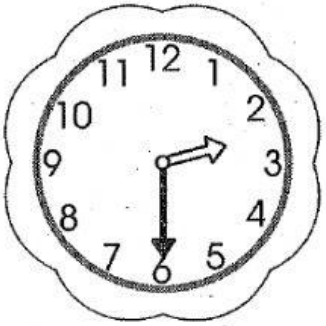

Half past _____

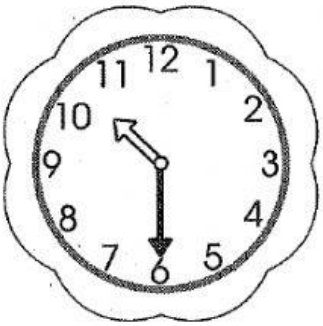

Half past _____

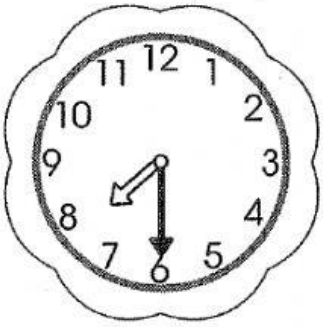

Half past _____

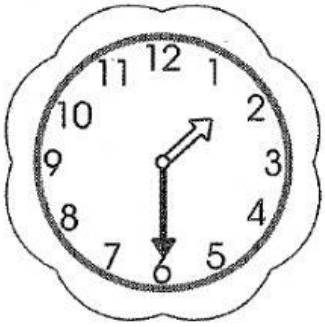

Half past _____

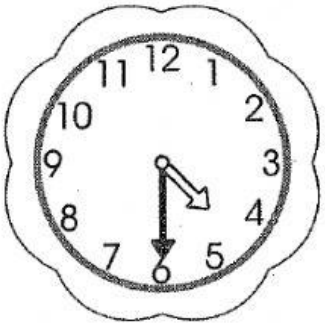

Half past _____

© Educational Publishing House Pte Ltd

LIVEWORKSHEETS