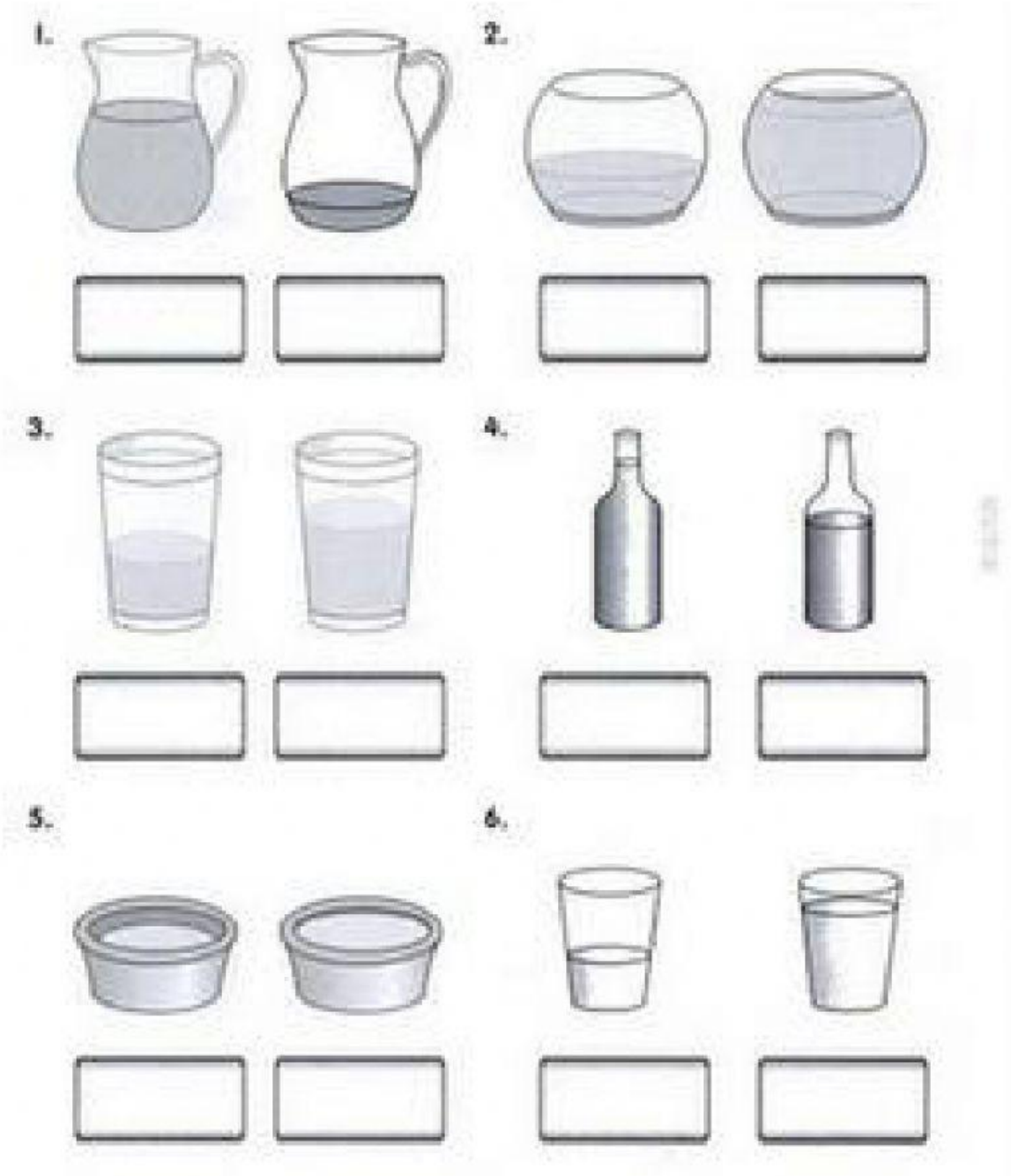

Compare the volume of the liquid. Choose more or less in the boxes.

LIVEWORKSHEETS