NAME_____ Grade 1 A and B

Unit 8- Multiplying Numbers- Arrays

Select which one is an array.

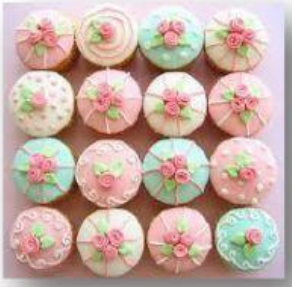

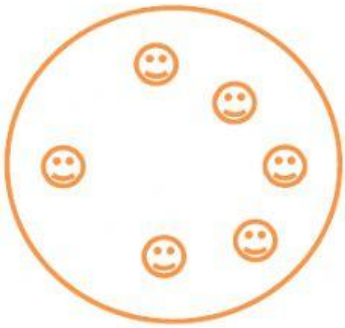

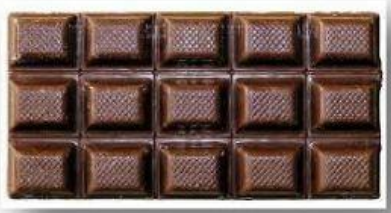

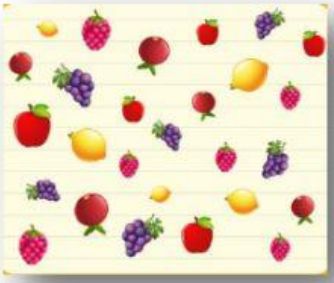

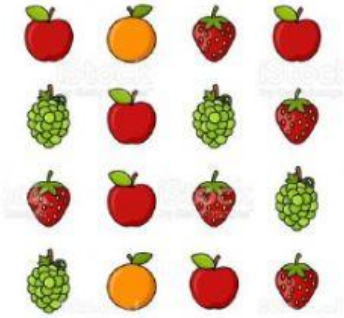

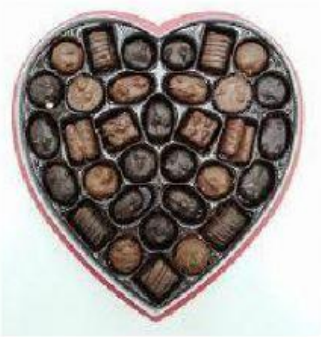

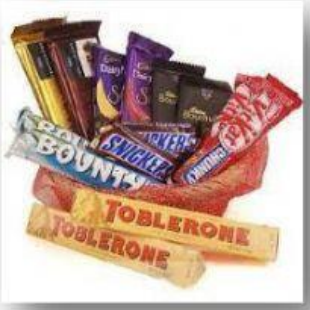

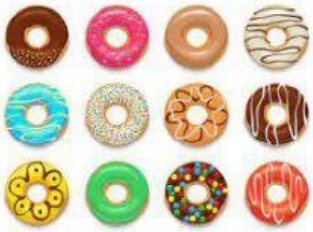

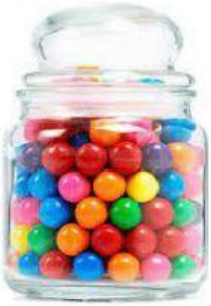

MS POONAM

LIVEWORKSHEETS