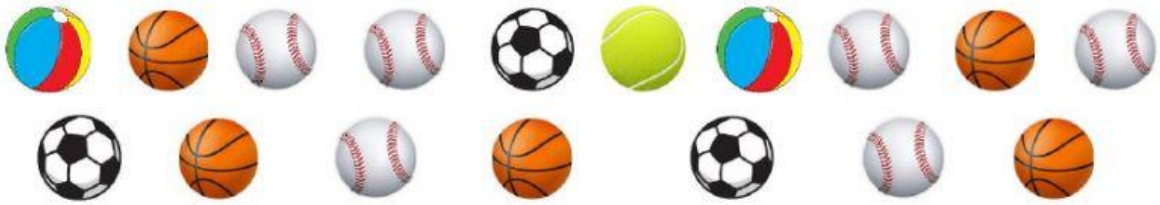

Number of Balls				

1. How many beach balls are there? _____

2. How many balls are there in all? _____

3. Do you have more football or basketball? _____

4. Which ball is least? _____

football cricket ball tennis ball baseball

beach ball

LIVEWORKSHEETS

LIVEWORKSHEETS