Name _____

Solve each addition problem by counting on.

6 6	plus +	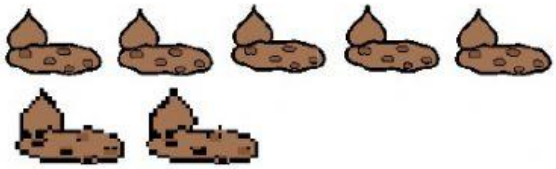	equal =	
10 10	plus +	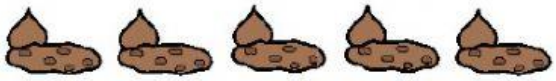	equal =	
4 4	plus +	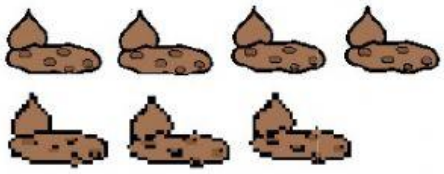	equal =	
7 7	plus +	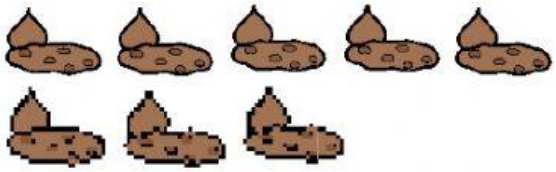	equal =	
3 3	plus +	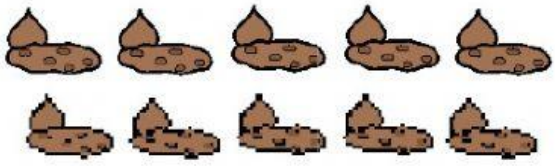	equal =	
9 9	plus +	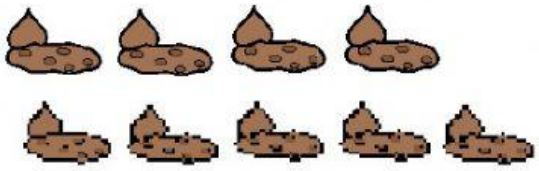	equal =	
5 5	plus +	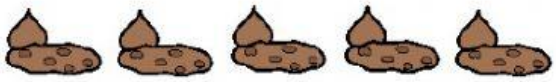	equal =	

LIVEWORKSHEETS