Let's Learn!

Division with Regrouping in Tens and Ones

1

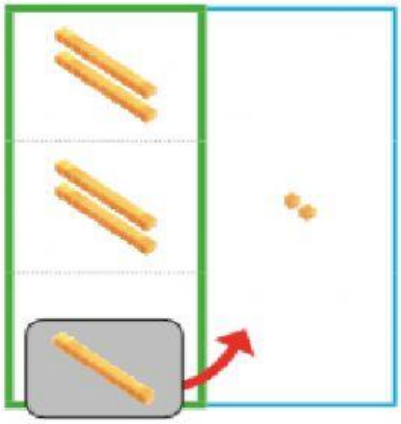

Fandi has 52 fish. He shares them with his friend.
How many fish does each boy get?

52 ÷ 2 = ?

First, divide the **tens** by 2.
5 tens ÷ 2
= 2 tens in each group with remainder 1 ten

```
   2
2) 5 2
   4
   1
```

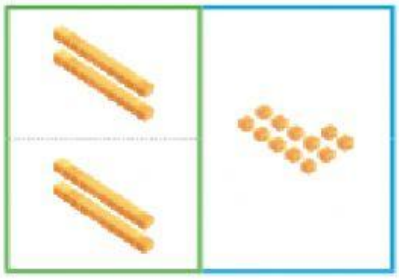

Regroup the 1 ten.
1 ten = 1 0 ones

Add the ones.
10 ones + 2 ones = 12 ones

```
   2
2) 5 2
   4
   1 2
```

Continued on next page

LIVEWORKSHEETS

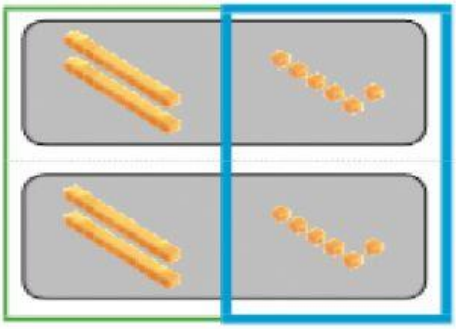

Then, divide the **ones** by 2.
12 ones ÷ 2
= 6 ones in each group

```
   2 | 6
2) 5  2
   4
   ----
   1  2
   1 | 2
   ----
      0
```

So, 52 ÷ 2 = 26.

Each boy gets 26 fish.

2

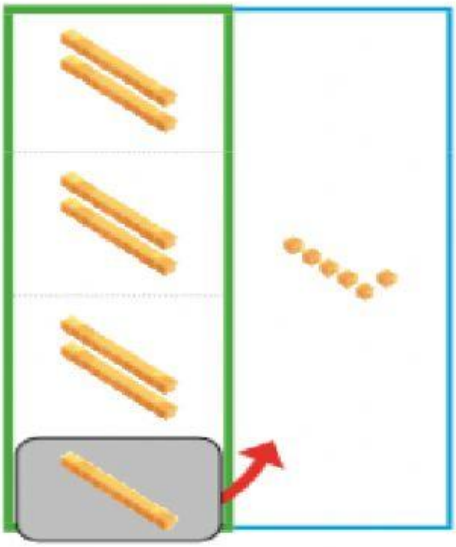

Divide 76 by 3.

76 ÷ 3 = ?

First, divide the **tens** by 3.
7 tens ÷ 3
= 2 tens in each group
with remainder 1 ten

```
   [ ]
3) 7  6
   [ ]
   ----
   [ ]
```


LIVEWORKSHEETS

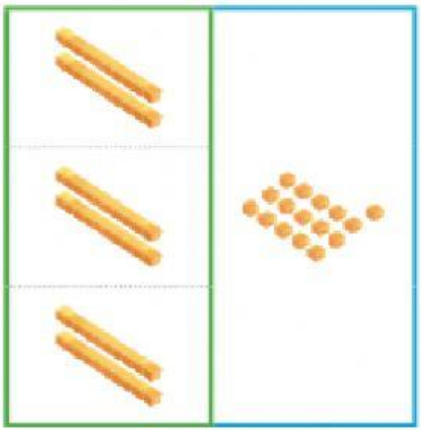

Regroup the 1 ten.

1 ten = 10 ones

Add the ones.

10 ones + 6 ones = 16 ones

```
   2
3) 7 6
   6
   ___
```

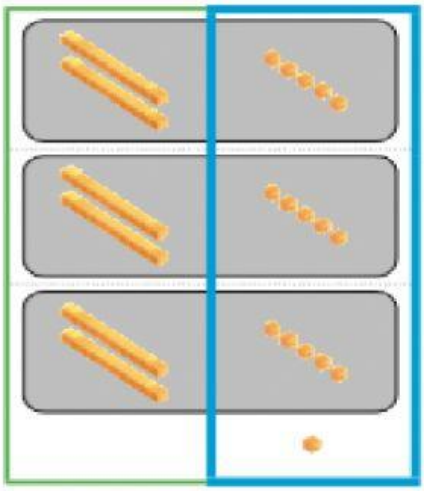

Then, divide the **ones** by 3.

16 ones ÷ 3

= 5 ones in each group with

remainder 1 one

```
   2 ___
3) 7 6
   6
   ___
   1 6
   ___
     1
```

So, 76 ÷ 3 = ____ R ____.

LIVEWORKSHEETS